6 CONVERTING UNITS

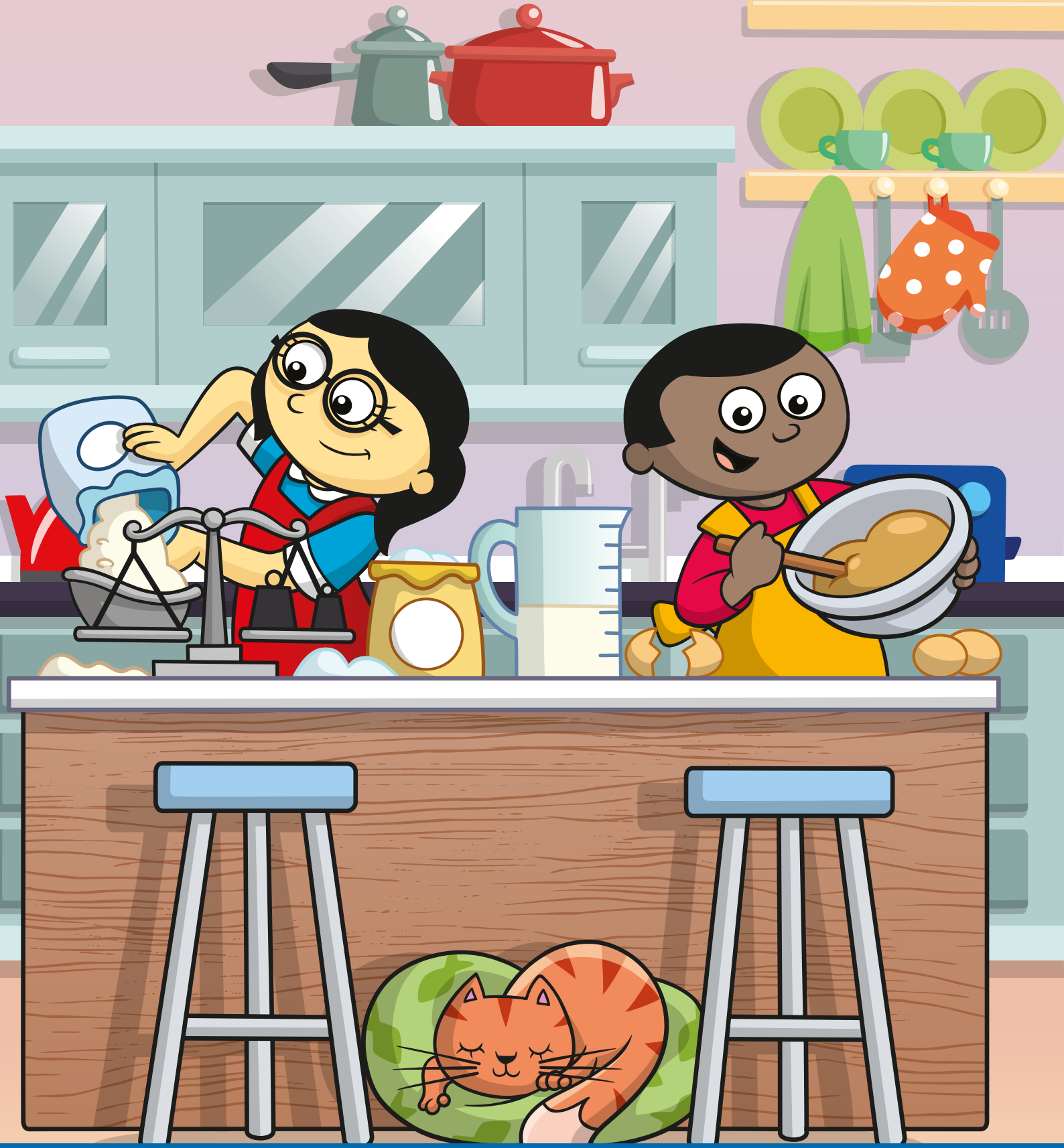

From White Rose Maths schemes for Year 6 Spring Term

BLOCK 4 - CONVERTING UNITS

1 Choose an appropriate unit of measure for each item.

cm | m | kg | km | g

The mass of a letter _____

The length of a football pitch _____

The length of a pencil _____

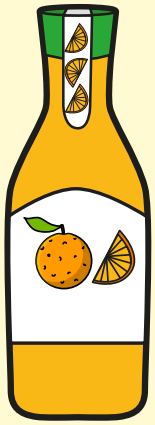

2 Circle the most appropriate estimate for the capacity of the juice bottle.

225 litres | 225 millilitres | 225 grams

© White Rose Maths 2020

3

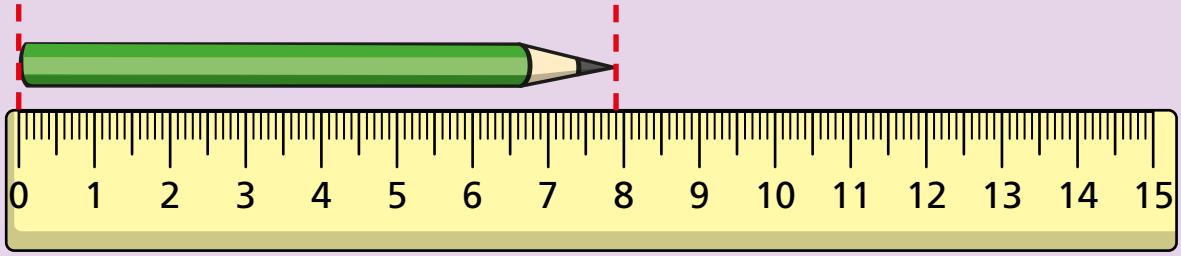

What is the length of the pencil?

Write your answer in centimetres. ☐ cm

Write your answer in millimetres. ☐ mm

4 Complete the sentences.

200 cm is the same as ☐ m.

1.5 kg is the same as ☐ g.

4.6 litres is the same as ☐ litres

and ☐ ml.

© White Rose Maths 2020

5 Complete the bar model.

1.9 litres	
ml	1,000 ml

6 How many metres are there in 32 km?

7 Write <, > or = to complete the statements.

120 seconds ◯ 2 minutes

16 mm ◯ 16 cm

800 g ◯ 0.08 kg

© White Rose Maths 2020

8

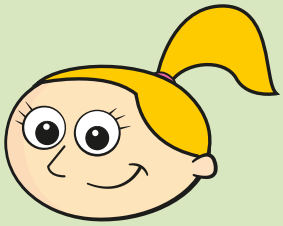

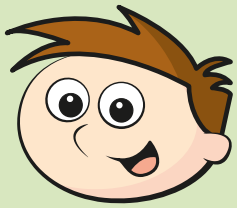

5 miles ≈ 8 km

Eva walks 15 miles.

How many kilometres has she walked?

Teddy walks 12 km.

How many miles has he walked?

9

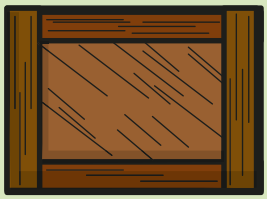

1 pound = 16 ounces

1 stone = 14 pounds

The mass of a large crate is 4 stone.

How many ounces does the crate weigh?

© White Rose Maths 2020

10

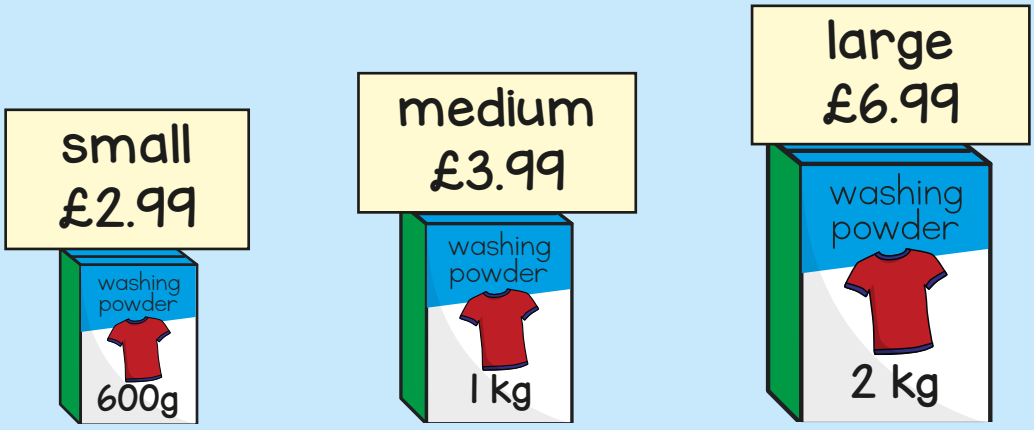

Boxes of washing powder come in three different sizes.

Whitney needs 6.2 kg of washing powder.

She buys two large boxes, one medium box and two small boxes.

Does Whitney have enough washing powder?

Show all your workings.

How much does Whitney spend on washing powder?

© White Rose Maths 2020

Answers

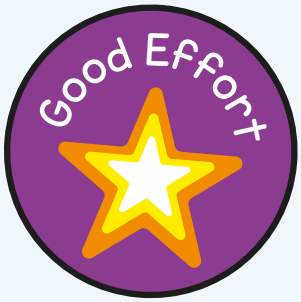

1. letter: **g** football pitch: **m** pencil: **cm**

2. **225 millilitres**

3. 7.9 cm 79 mm

4. 200 cm is the same as **2 m**.
   1.5 kg is the same as **1,500 g**.
   4.6 litres is the same as **4 litres** and **600 ml**.

5.

1.9 litres	
900 ml	1,000 ml

6. 32,000 m

7. 120 seconds **=** 2 minutes
   16 mm **<** 16 cm
   800 g **>** 0.08 kg

8. 24 km 7.5 miles

9. 896 ounces

10. Yes, she has the exact amount she needs.
    2 kg + 2 kg + 1 kg = 5 kg
    600 g + 600 g = 1.2 kg
    £23.95

© White Rose Maths 2020