# 5 ADDITION AND SUBTRACTION

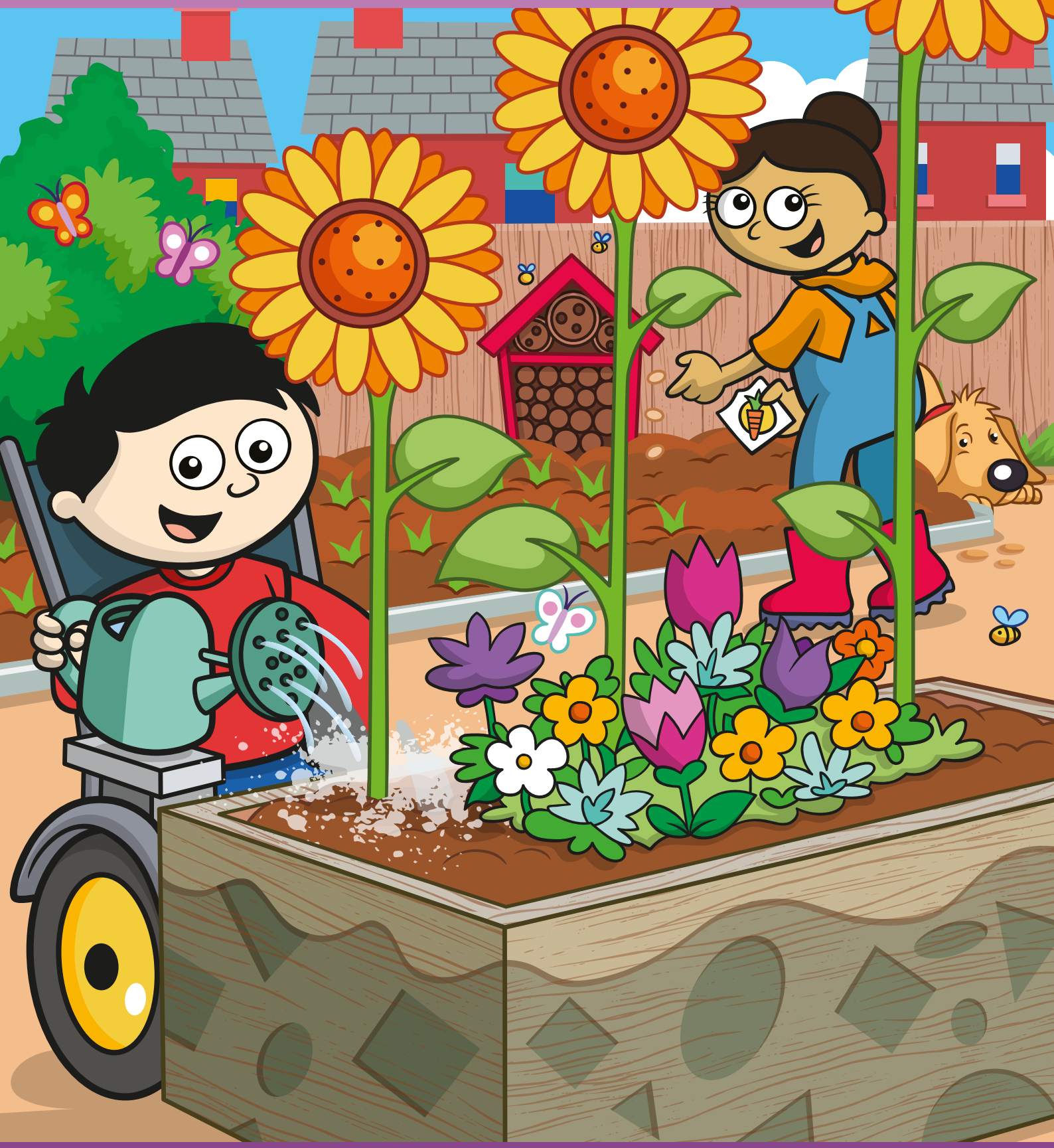

From White Rose Maths schemes for Year 5 Autumn Term

**BLOCK 2 - ADDITION AND SUBTRACTION**

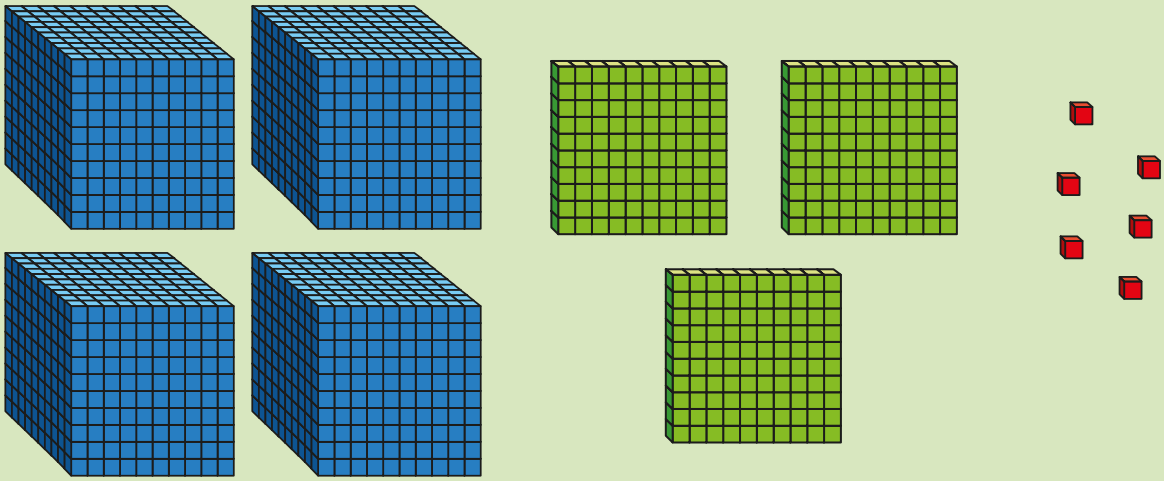

1 Mo represents a number using counters.

| 1,000s | 100s | 10s | 1s |
|---|---|---|---|
| 1,000 1,000 | 100 100 100 100 100 | 10 10 10 10 10 | 1 1 1 1 1 1 |

Alex represents a number using base 10

What is the total of their numbers?

© White Rose Maths 2020

**2**

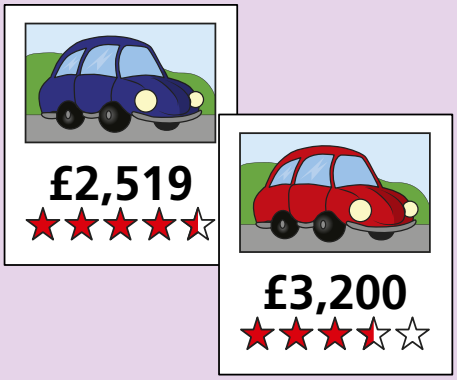

Mr Khan's car cost £2,519

Mrs Khan's car cost £3,200

What is the difference between the cost of the two cars?

**3**

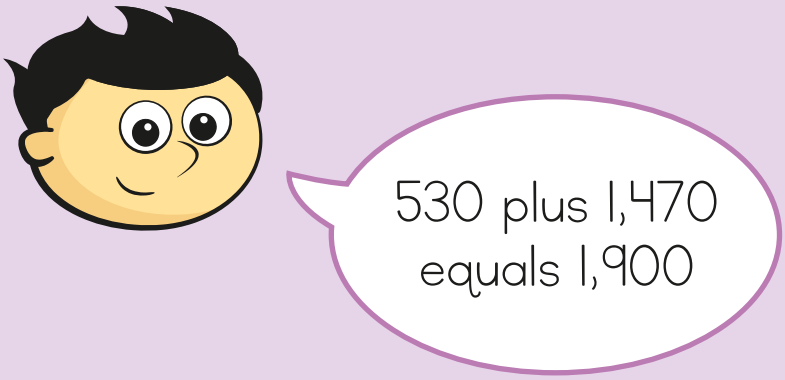


Use a subtraction to show that Jack is wrong.

© White Rose Maths 2020

**4** Fill in the missing number on the bar model.

| 16,370 | | |
|---|---|---|
| 4,280 | | 490 |

**5** Complete the calculations.

10,700 + 4,810 = 9,700 + ☐

10,700 + 4,810 = 10,400 + ☐

© White Rose Maths 2020

**6** The numbers in this sequence decrease by the same amount each time.

Complete the sequence.

| | | | |
|---|---|---|---|
| 75,480 | 74,580 | 73,680 | |

**7**

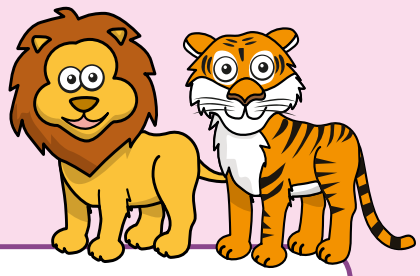

On Saturday, a zoo has 52,652 visitors.

On Sunday, the zoo has 11,200 more visitors than on Saturday.

The zookeeper says, "We have had over one hundred thousand visitors across the two days."

Do you agree with the zookeeper?

Explain your answer.

© White Rose Maths 2020

**8** Work out the calculations.

10,000 − 5,682

184,000 + 6,200

**9** Work out the missing number.

92,893 − ☐ = 74,182 + 2,700

© White Rose Maths 2020

**10** Fill in the missing digits.

| | | | | | | | |
|---|---|---|---|---|---|---|---|
| | | | | | | | |
| | | 4 | 7 | | 4 | 6 | |
| | − | | 3 | 5 | 2 | 9 | |
| | | 4 | 3 | 8 | | 7 | |
| | | | | | | | |

**11**

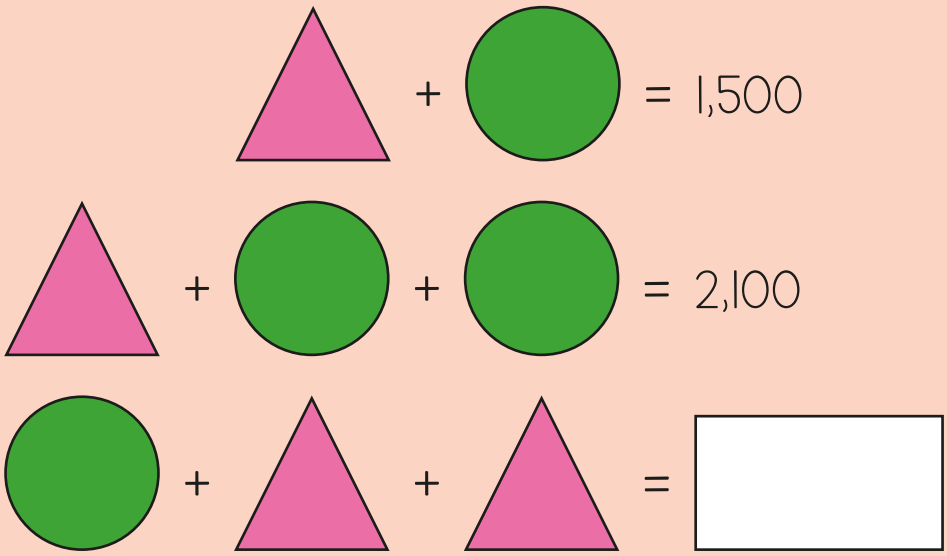

Find the missing sum.

© White Rose Maths 2020

# Answers

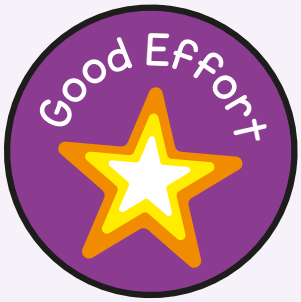


1 6,862

2 £681

3

| | | | | |
|---|---|---|---|---|
| | 1 | 9 | 0 | 0 |
| − | 1 | 4 | 7 | 0 |
| | | 4 | 3 | 0 |

| | | | | |
|---|---|---|---|---|
| | 1 | 9 | 0 | 0 |
| − | | 5 | 3 | 0 |
| | 1 | 3 | 7 | 0 |

4

| | | |
|---|---|---|
| 16,370 | | |
| 4,280 | 11,600 | 490 |

5 10,700 + 4,810 = 9,700 + 5,810

10,700 + 4,810 = 10,400 + 5,110

6 72,780

7 Yes, I agree with the zookeeper.

Because 52,652 + 11,200 = 63,852 visitors on Sunday.

| | | | | | | |
|---|---|---|---|---|---|---|
| | | 5 | 2 | 6 | 5 | 2 |
| + | | 6 | 3 | 8 | 5 | 2 |
| | 1 | 1 | 6 | 5 | 0 | 4 |

The zoo had 116,504 visitors across the two days.

8 4,318 190,200

9 92,893 − **16,011** = 74,182 + 2,700

10

| | | | | | |
|---|---|---|---|---|---|
| | 4 | 7 | 3 | 4 | 6 |
| − | | 3 | 5 | 2 | 9 |
| | 4 | 3 | 8 | 1 | 7 |

11 600 + 900 + 900 = 2,400

© White Rose Maths 2020