4 ADDITION AND SUBTRACTION

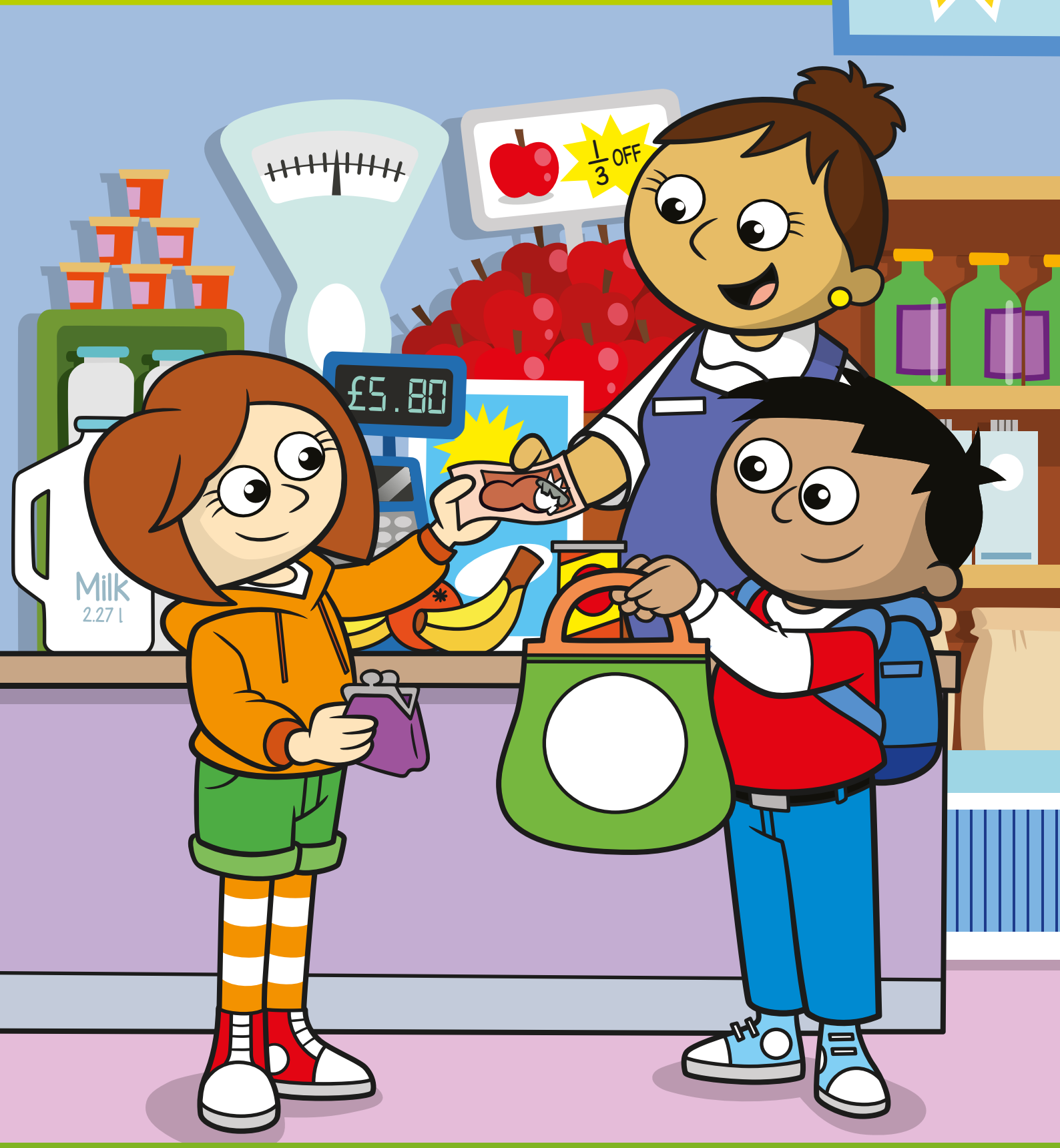

From White Rose Maths schemes for Year 4 Autumn Term

BLOCK 2 - ADDITION AND SUBTRACTION

1 Here is a number.

Thousands	Hundreds	Tens	Ones
1,000 1,000 1,000 1,000	100 100		1 1 1 1 1 1

- Subtract 4 ones
- Add 3 thousands
- Subtract 2 hundreds

What is the new number? ☐

2 Fill in the missing digits.

			3		6	
	+	1	2	4		
		8		9	6	

© White Rose Maths 2020

3 Calculate 3,204 + 2,352

You can use the place value chart to help you.

Thousands	Hundreds	Tens	Ones
1,000 1,000 1,000	100 100		1 1 1 1
+ 1,000 1,000	100 100 100	10 10 10 10 10	1 1

© White Rose Maths 2020

4 Calculate 649 − 278

5

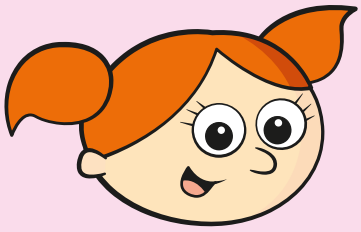

Arrange the digit cards to make a 4-digit number to complete the number sentence.

4	1	6	7

2,426 + 213 > ☐☐☐☐

How many different ways can you arrange the digits to complete the sentence?

© White Rose Maths 2020

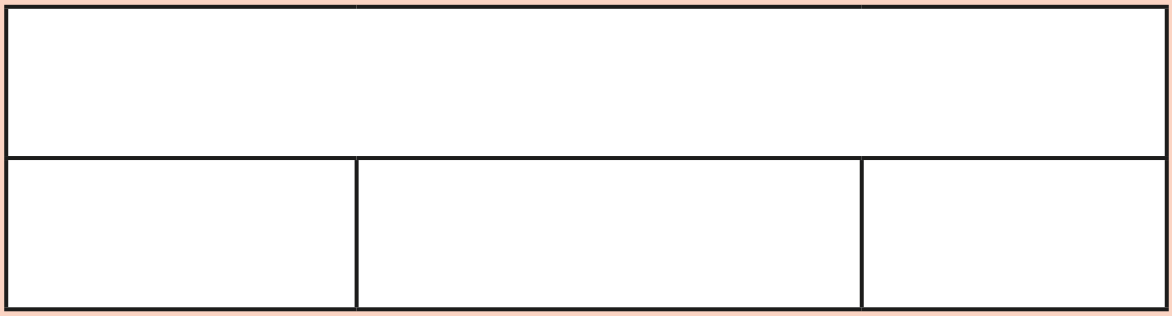

6 There are 5,677 people in a village.

1,952 are women, 2,803 are men and the rest are children.

Complete the bar model to represent this.

How many children are there?

© White Rose Maths 2020

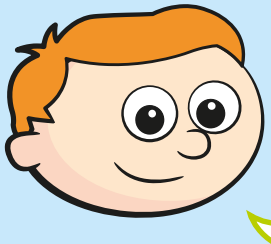

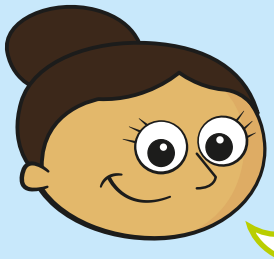

7 Ron and Dora have £1 between them.

Ron has 26p more than Dora.

How much do they each have?

Ron

I have got

Dora

I have got

© White Rose Maths 2020

8 813 + 496 = 496 + ☐

619 + 224 = 620 + ☐

2,379 + 4,412 = 3,379 + ☐

9

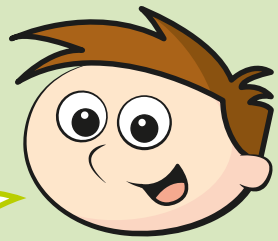

Teddy is asked to estimate the answer to 2,941 + 3,234

I think the answer will be close to 5,000 because I have rounded the numbers and added 2,000 and 3,000

What is wrong with Teddy's estimate?

What would be a better estimate? ☐

© White Rose Maths 2020

Answers

1. 7,002

2.

	7	3	5	6	
+	1	2	4	0	
	8	5	9	6	

3. 5,556

4. 371

5. 1,467 1,476 1,647 1,674 1,746 1,764

6.

5,677		
1,952	2,803	922

There are 922 children.

7. Ron has 63p
Dora has 37p

8. 813 + 496 = 496 + 813
619 + 224 = 620 + 223
2,379 + 4,412 = 3,379 + 3,412

9. Teddy hasn't rounded the numbers correctly because 2,941 is closer to 3,000 than 2,000, so we round it to 3,000
A better estimate would be an answer close to 6,000

© White Rose Maths 2020