3 PROPERTIES OF SHAPE

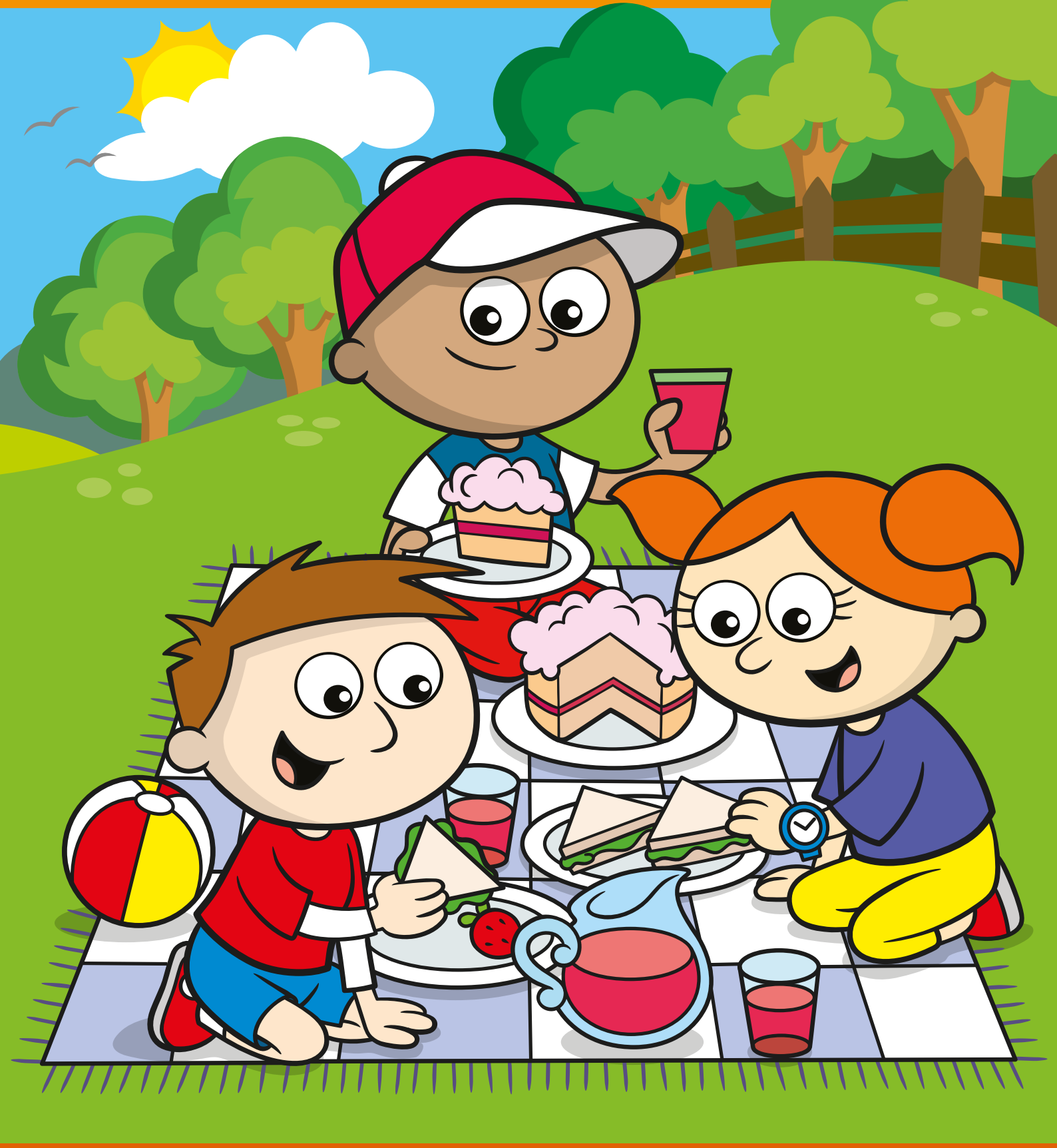

From White Rose Maths schemes for Year 3 Summer Term

BLOCK 3 - PROPERTIES OF SHAPE

1 Circle the letters that have right angles.

I X F N

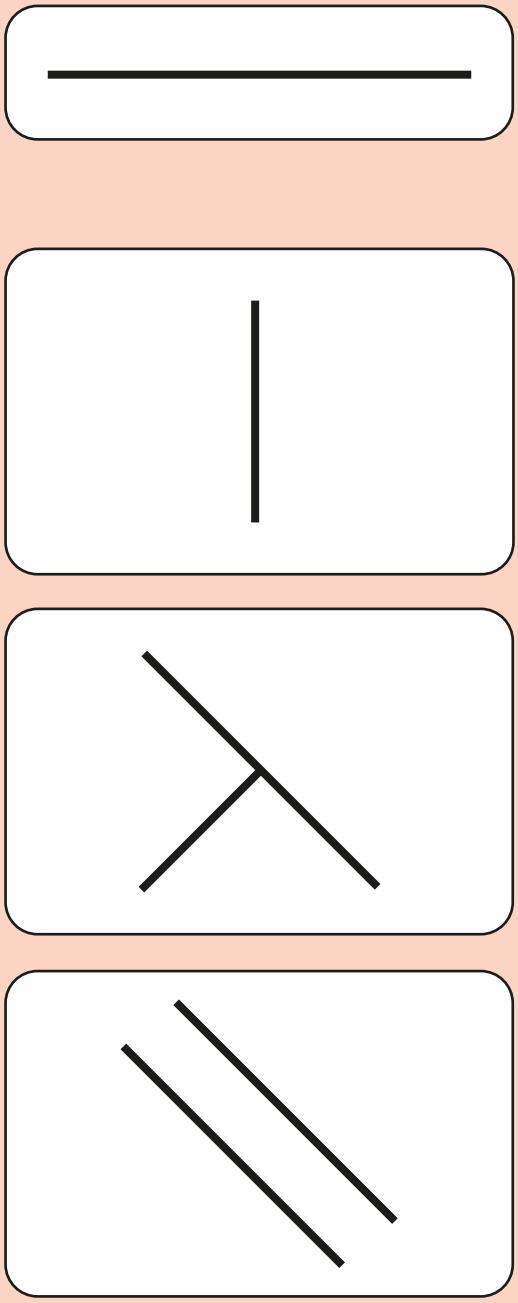

2 Match the labels to the lines they describe.

parallel

horizontal

vertical

perpendicular

© White Rose Maths 2020

3 Circle the angles that are acute.

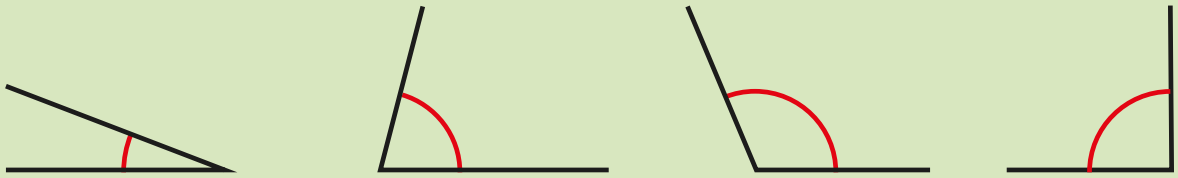

4 This ladybird has made a turn.

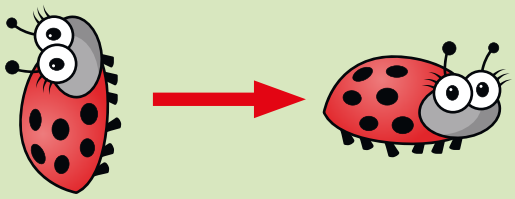

Choose a word to complete each sentence.

clockwise **anticlockwise**

The ladybird has made a quarter turn

_____

The ladybird has made a three-quarter turn

_____

© White Rose Maths 2020

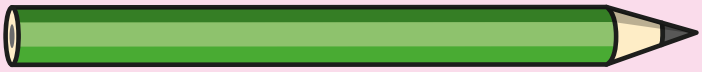

5 Measure the pencil to the nearest millimetre.

mm

6 Draw a line that is 6 cm 8 mm long.

© White Rose Maths 2020

7

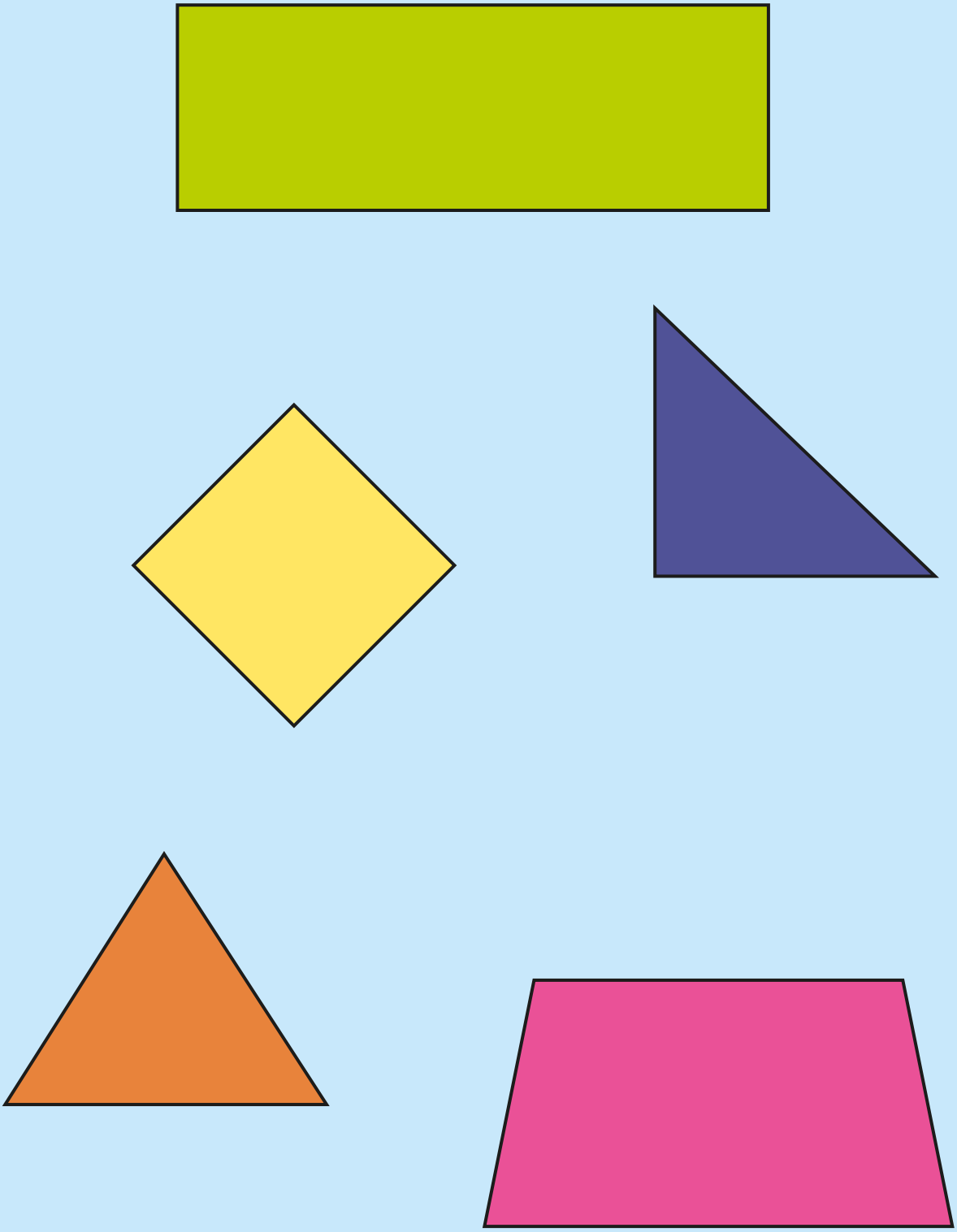

Here are some 2D shapes.

Tick the shapes that have perpendicular lines.

© White Rose Maths 2020

8 Complete the table.

Shape	Faces	Edges	Vertices
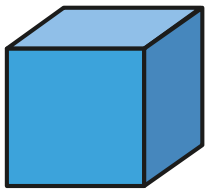 cube	6		
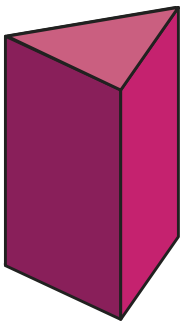 triangular prism			6
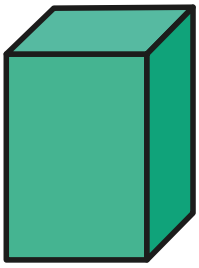 cuboid			

© White Rose Maths 2020

Answers

1 I X F N

2

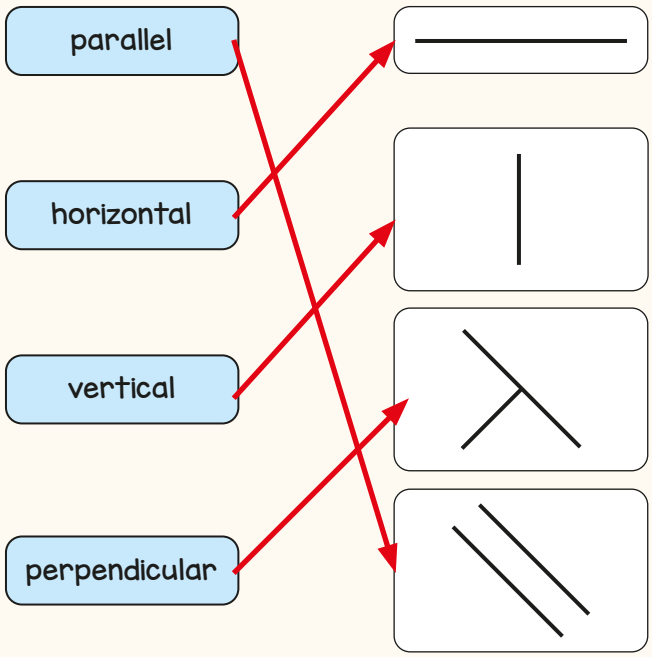

3

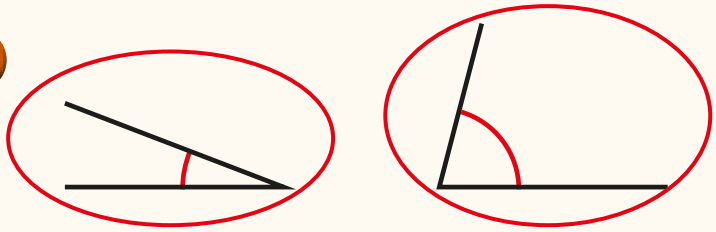

4 clockwise anticlockwise

5 The pencil has been measured accurately.

6 A line measuring 6.8 cm has been drawn.

© White Rose Maths 2020

7

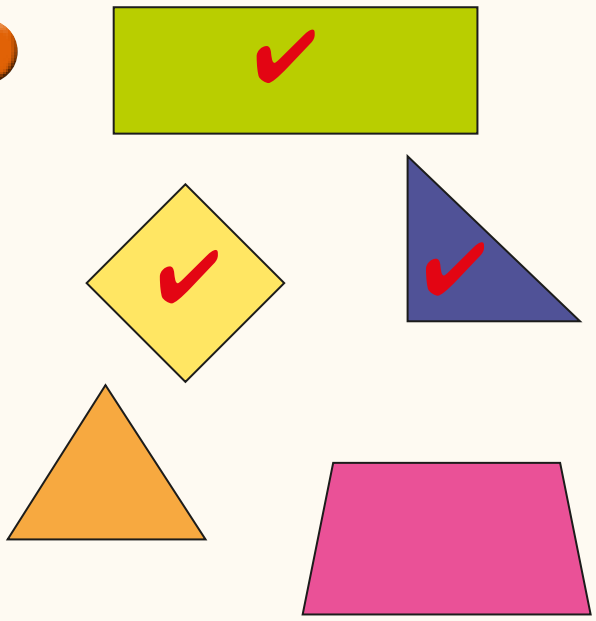

8

Shape	Faces	Edges	Vertices
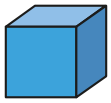 cube	6	12	8
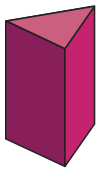 triangular prism	5	9	6
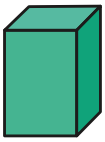 cuboid	6	12	8

© White Rose Maths 2020