3 PLACE VALUE

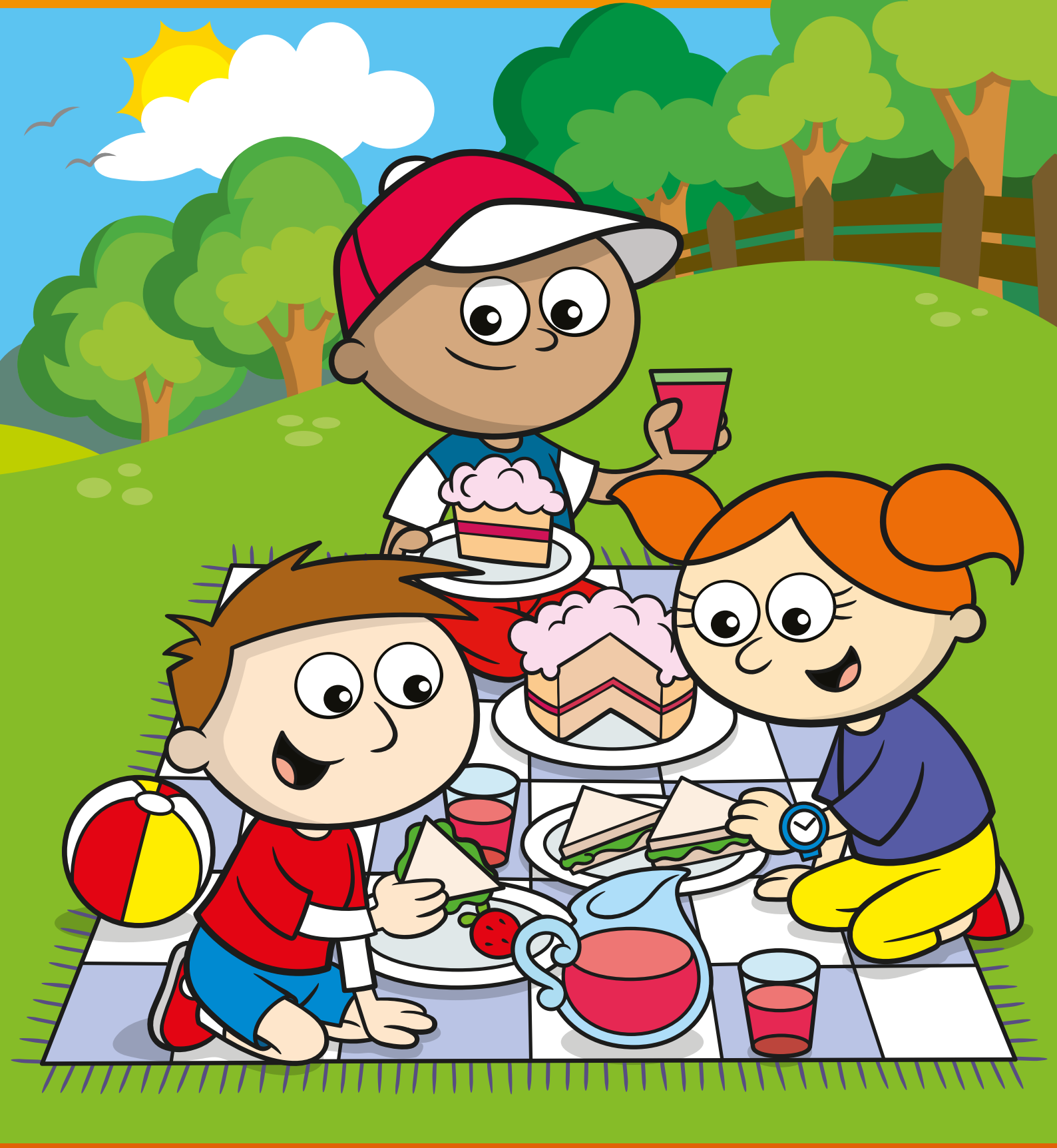

From White Rose Maths schemes for Year 3 Autumn Term

BLOCK 1 - PLACE VALUE

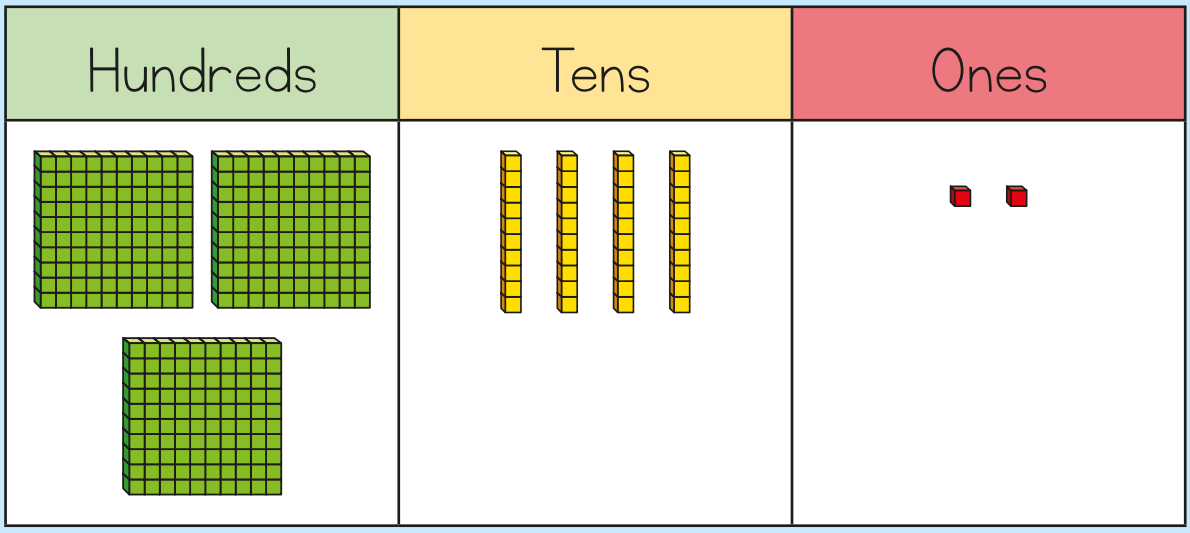

1 Annie has made a number.

What number has Annie made?

Is the number odd or even? _____

How do you know?

2 Circle the number that has the digit 5 in the tens column.

725 572 257

© White Rose Maths 2020

3 Ron is making a number using some counters.

He chooses 6 counters.

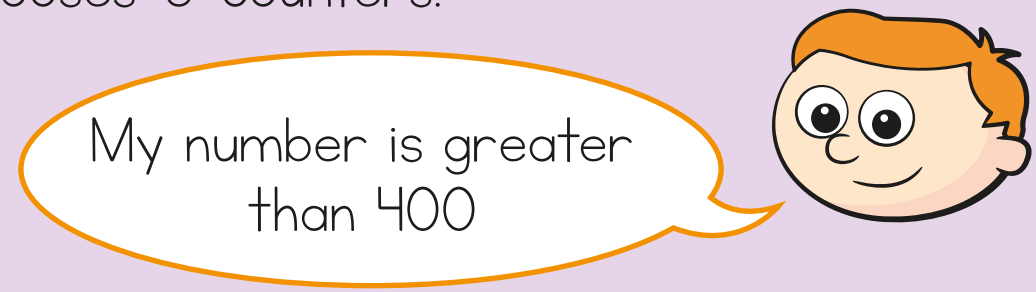

List 3 different numbers Ron could have made.

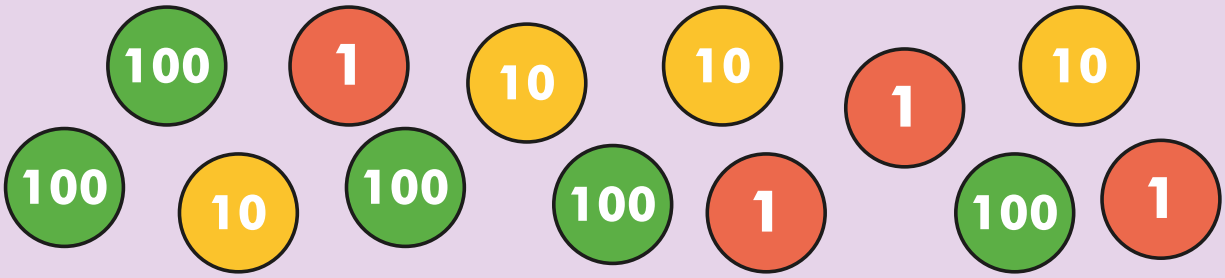

4 Match the numbers.

five hundred and five	550
five hundred and fifty-five	505
five hundred and fifty	555

© White Rose Maths 2020

5 Fill in the missing numbers.

362	372	382				

6

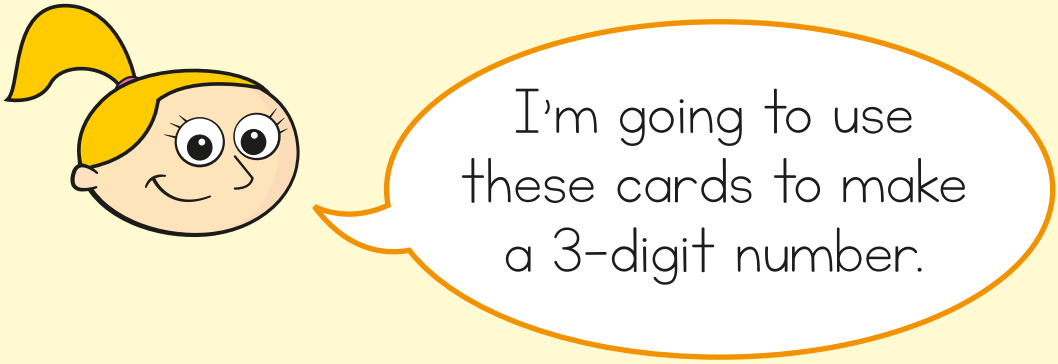

Here are some digit cards.

3 4 6

Write all the numbers between 350 and 550 that Eva can make.

© White Rose Maths 2020

7 What is 100 less than 656?

What is 10 more than 397?

What is 10 less than 309?

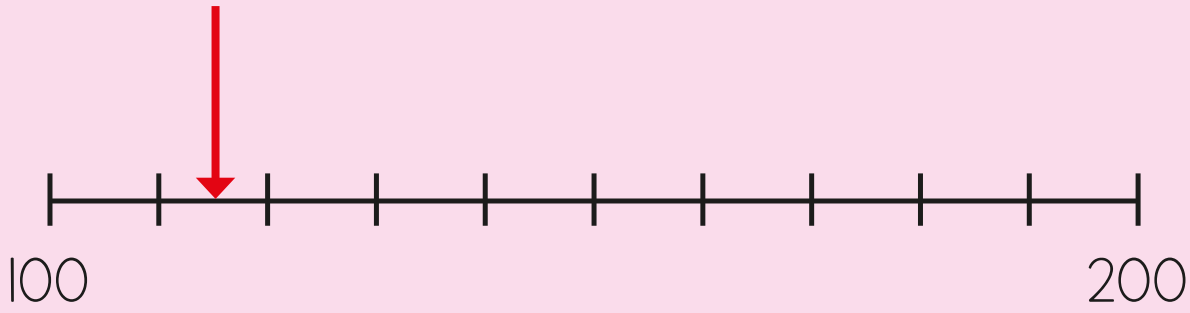

8 What number is the arrow pointing to?

© White Rose Maths 2020

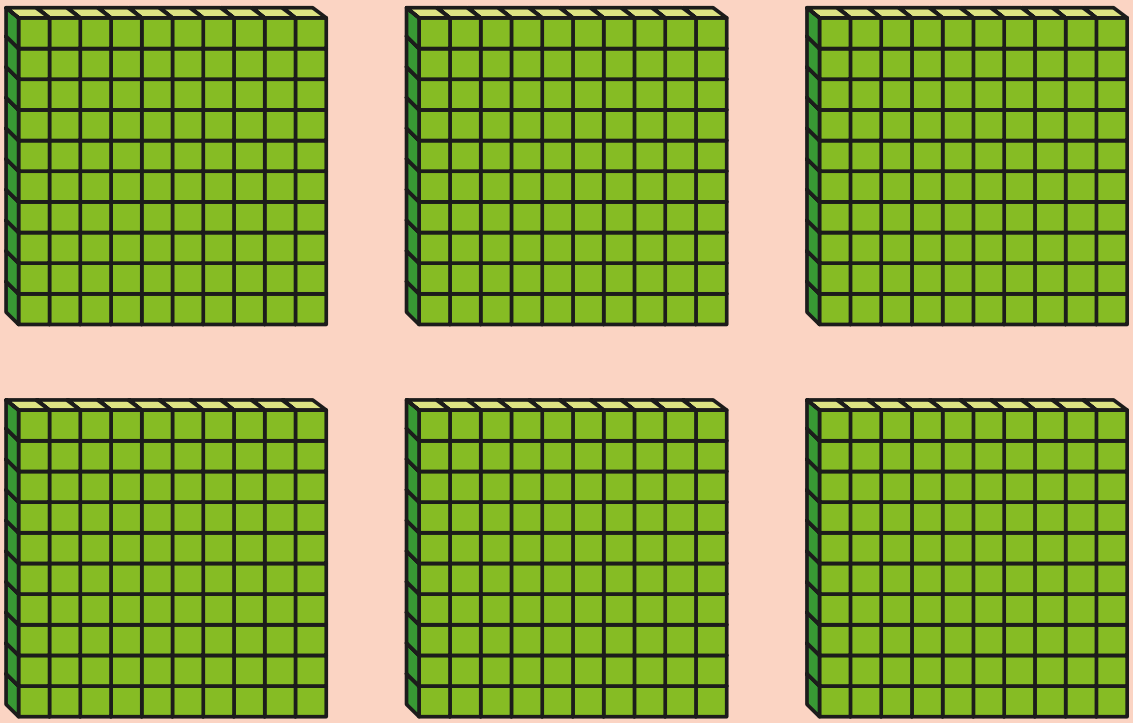

9 How many tens are there in 600?

© White Rose Maths 2020

Answers

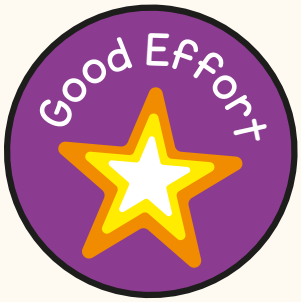

1. 342

   even, because it is divisible by 2

2. 257

3. 402, 411, 420, 501, 510

4.

five hundred and five	550
five hundred and fifty-five	505
five hundred and fifty	555

5.

362	372	382	392	402	412	422

6. 364, 436, 463

7. 556, 407, 299

8. 115

9. 60 tens

© White Rose Maths 2020