2 MEASUREMENT

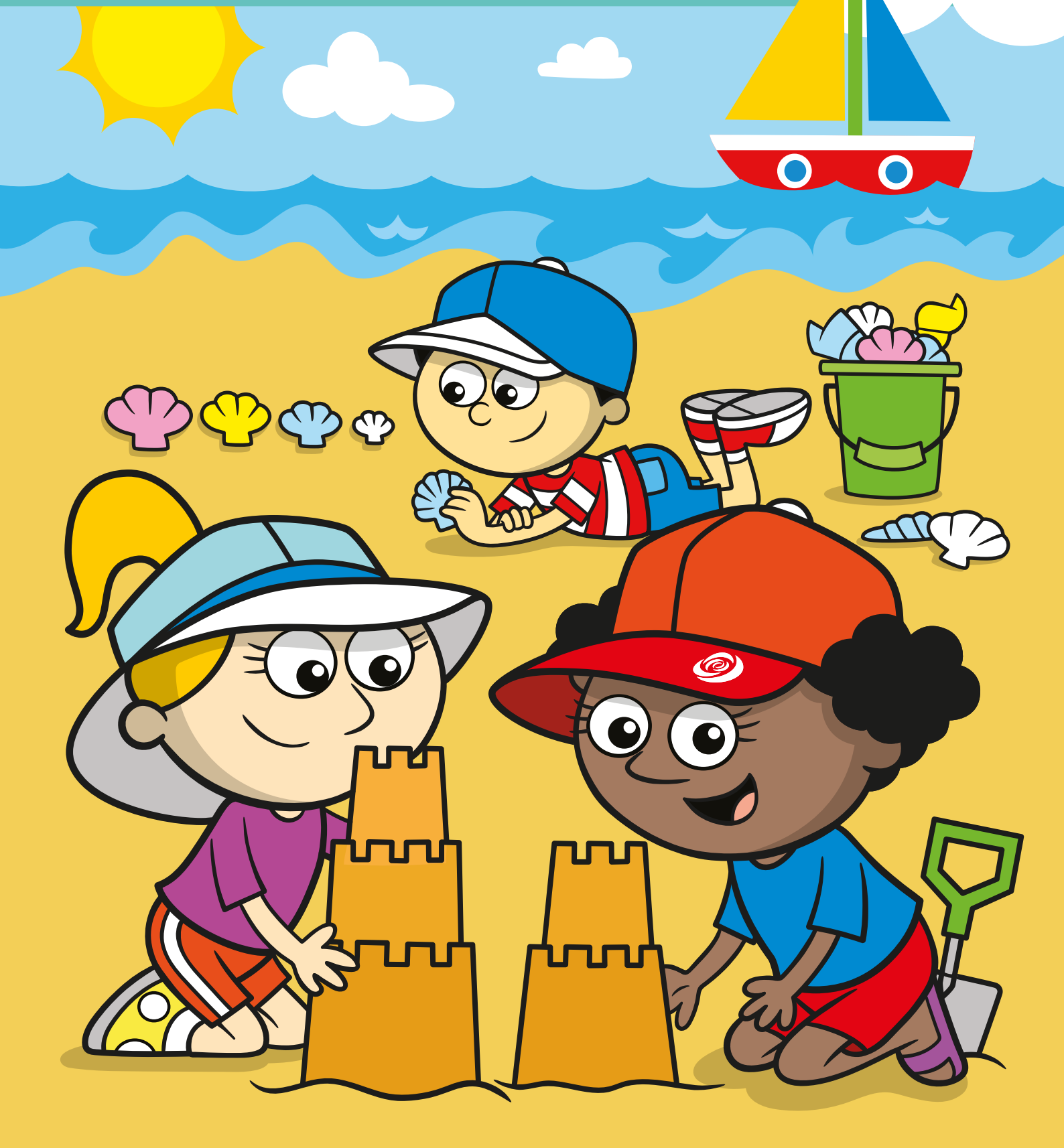

From White Rose Maths schemes for Year 2 Summer Term

BLOCK 3 - MEASUREMENT

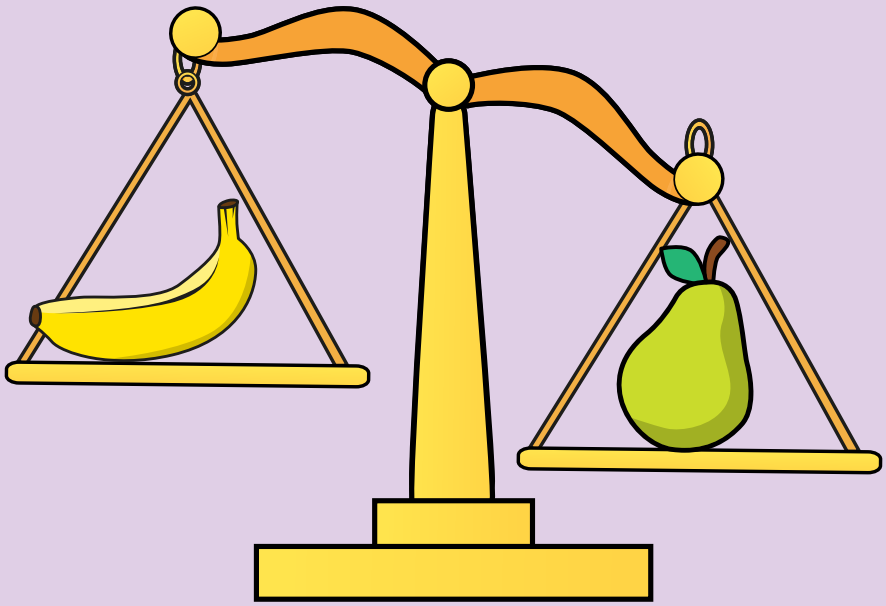

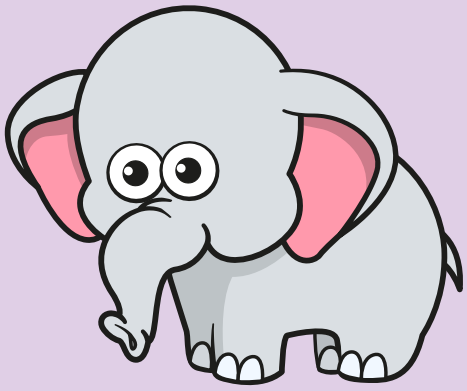

1 Complete the sentences.

Use the word bank to help you.

banana

pear

The _____ is heavier.

The _____ is lighter.

© White Rose Maths 2020

2 Match each image to the best unit of measure.

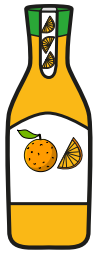

capacity of a bottle

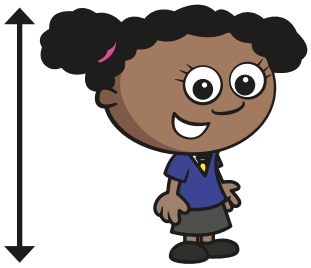

height of Whitney

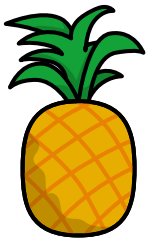

mass of a pineapple

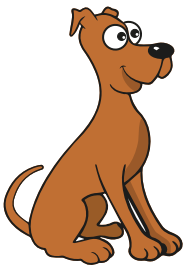

mass of a dog

kilograms

millilitres

centimetres

grams

© White Rose Maths 2020

3

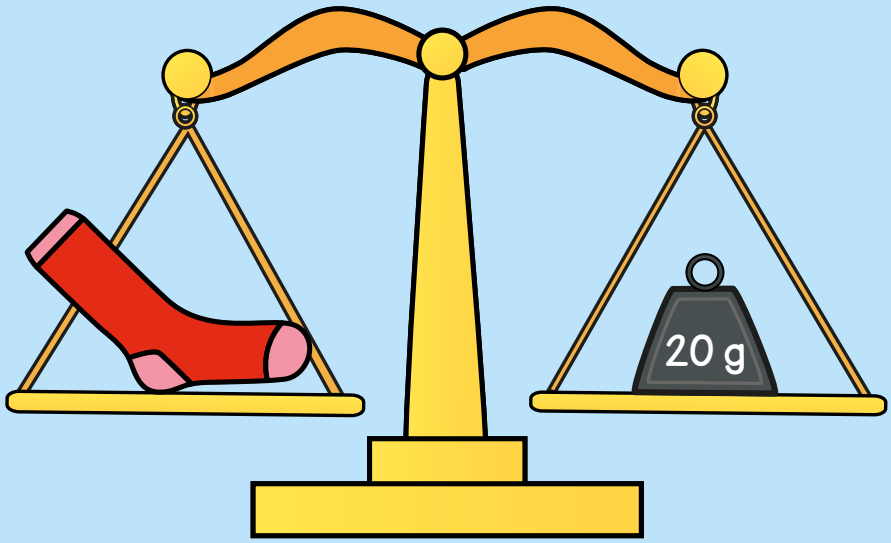

One sock weighs 20 g.

How much would a pair of socks weigh?

☐ g

How many socks would weigh 100 g?

© White Rose Maths 2020

4

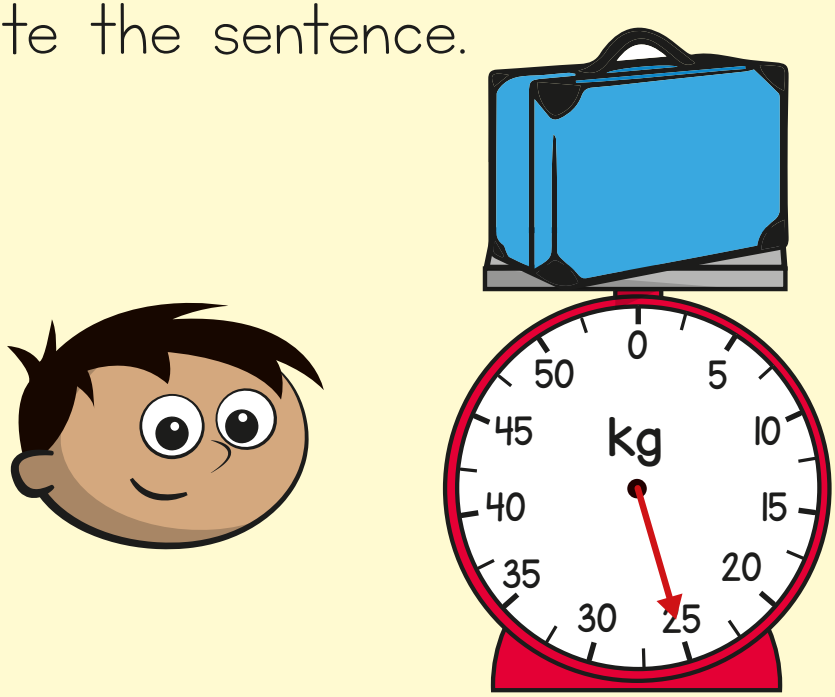

Complete the sentence.

Amir's suitcase weighs ☐ kg.

Amir takes some items out of his suitcase.

The suitcase now weighs 12 kg.

What is the mass of the items Amir takes out?

© White Rose Maths 2020

5

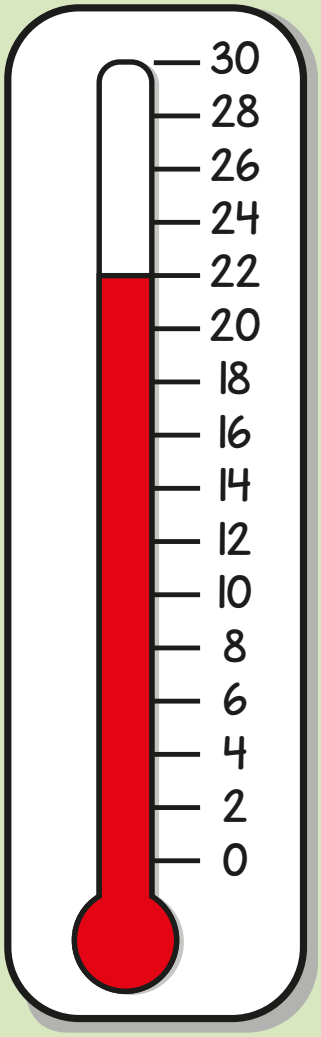

yesterday

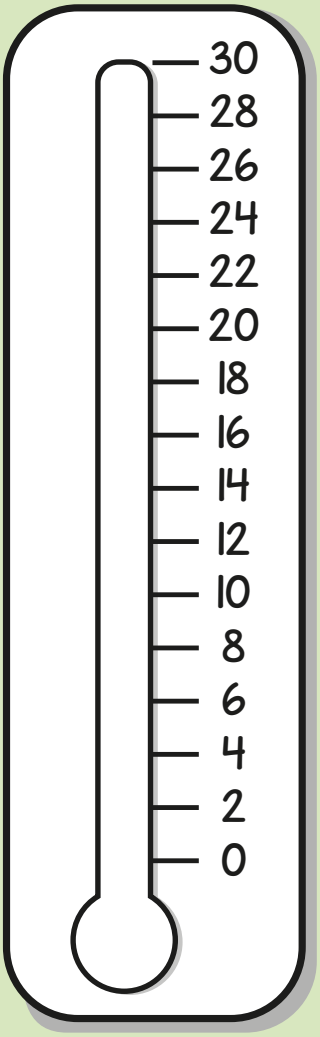

today

What was the temperature yesterday?

°C

Today, the temperature is 8 degrees cooler than it was yesterday.

Shade the thermometer to show this.

© White Rose Maths 2020

6 A flask has a capacity of 80 ml.

A cup has a capacity of 5 ml.

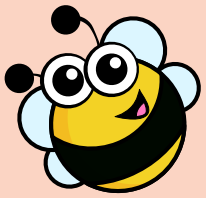

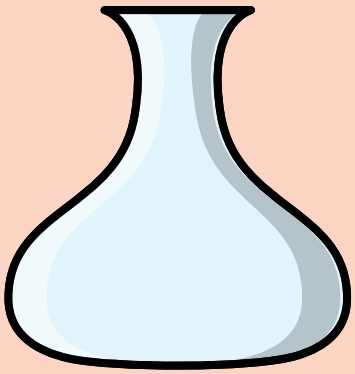

80 ml

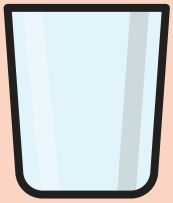

5 ml

Jack uses the cup to fill the flask.

How many cups does Jack use?

© White Rose Maths 2020

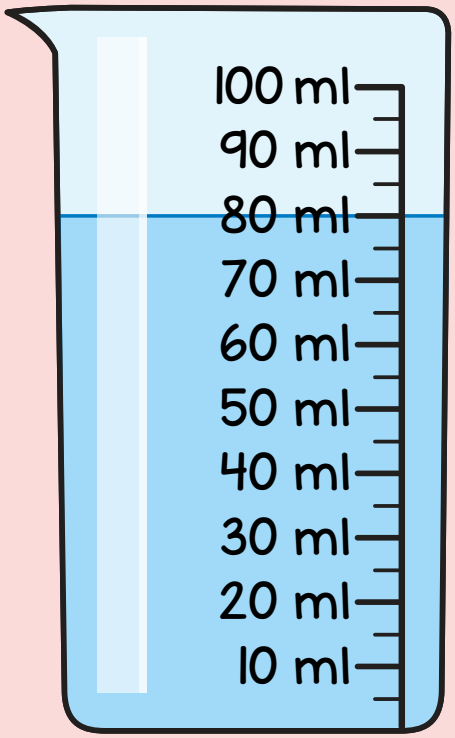

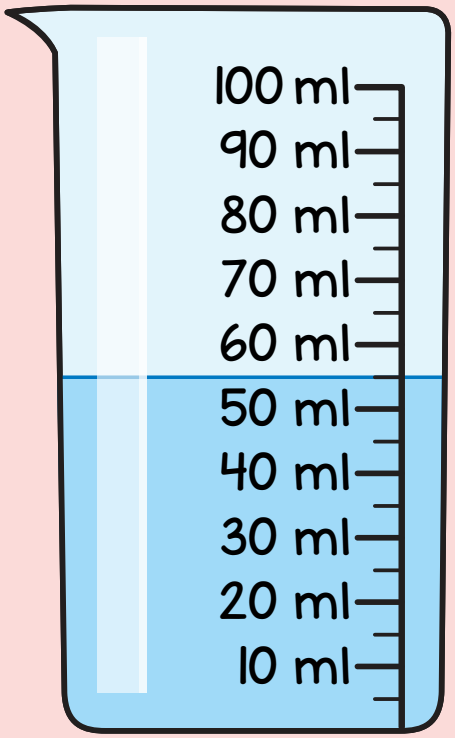

7 How much water is in each container?

☐ ml

☐ ml

© White Rose Maths 2020

Answers

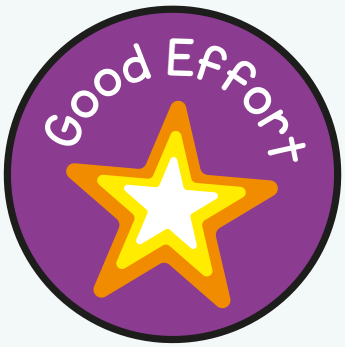

1. The **pear** is heavier.
   The **banana** is lighter.

2. 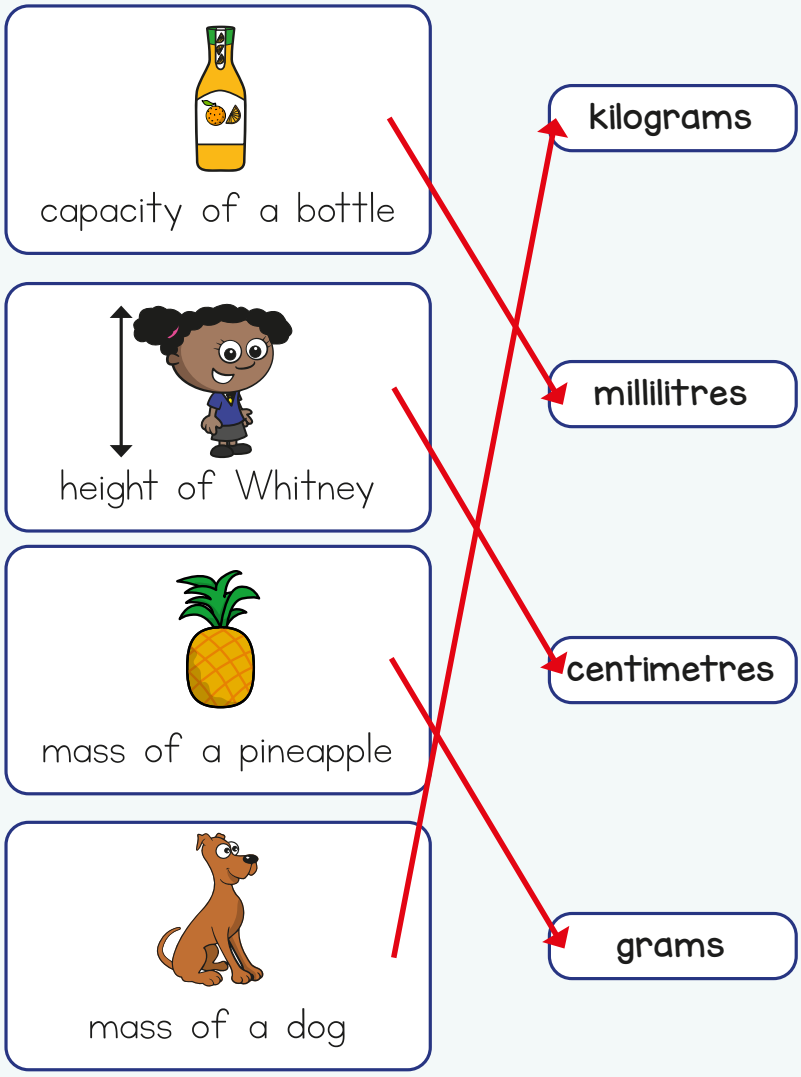

3. 40 g

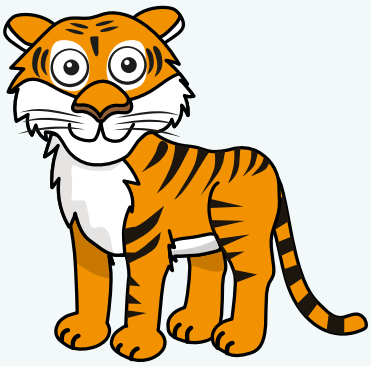

   5 socks

© White Rose Maths 2020

4 13 kg

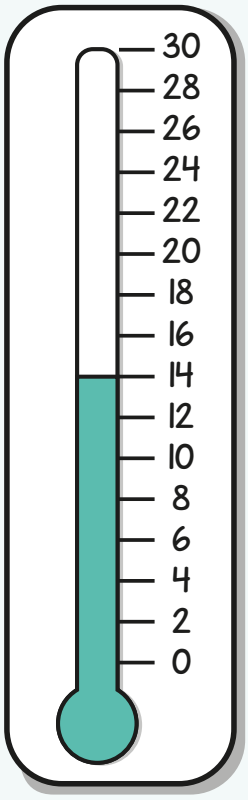

5 22°C

6 16 cups

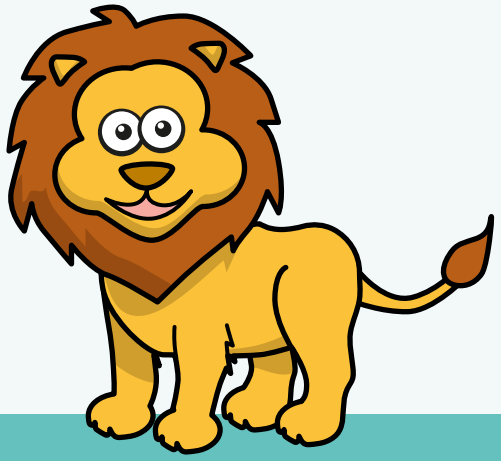

7 80 ml 55 ml

© White Rose Maths 2020