2 POSITION AND DIRECTION

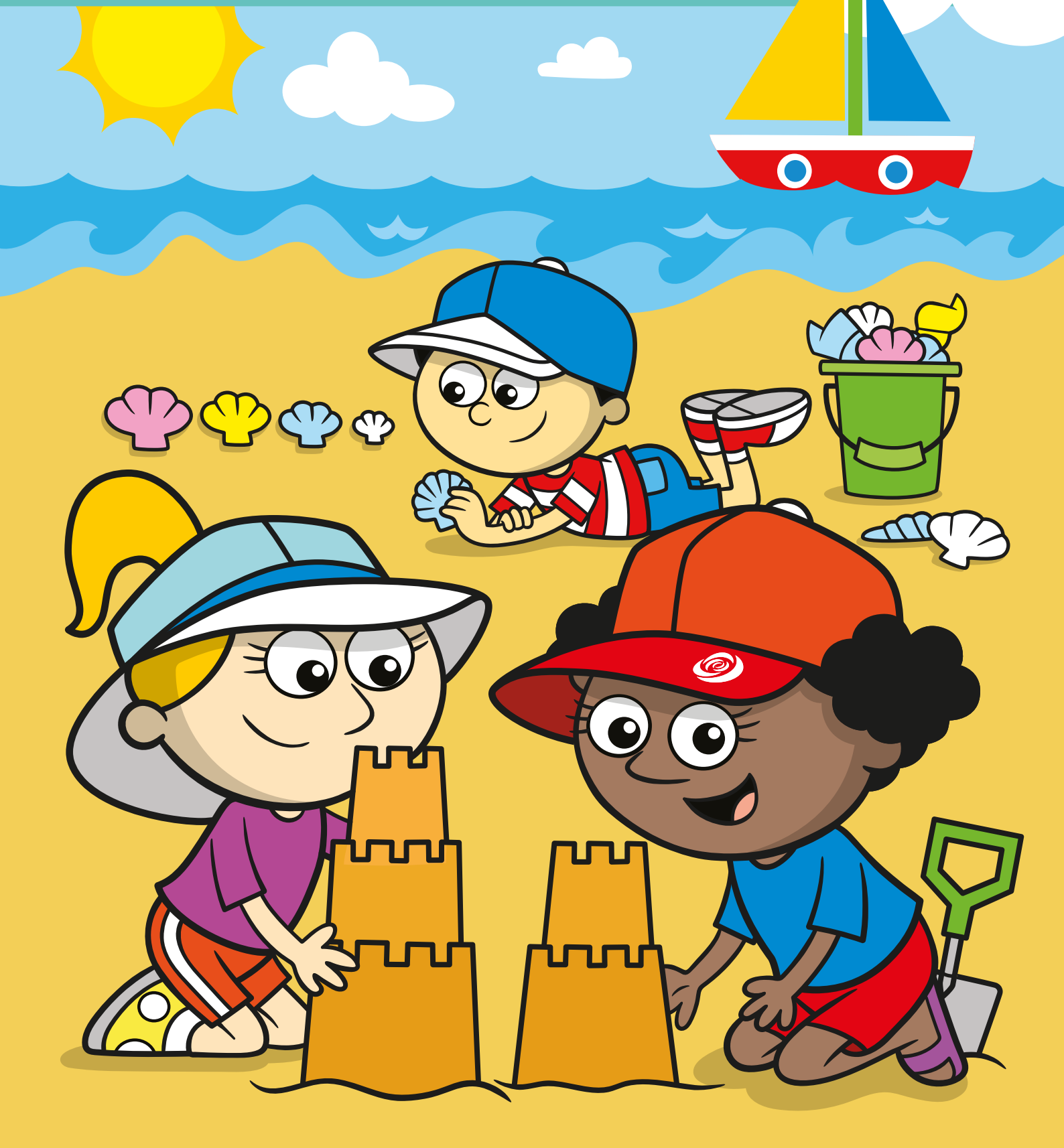

From White Rose Maths schemes for Year 2 Summer Term

BLOCK 1 - POSITION AND DIRECTION

1

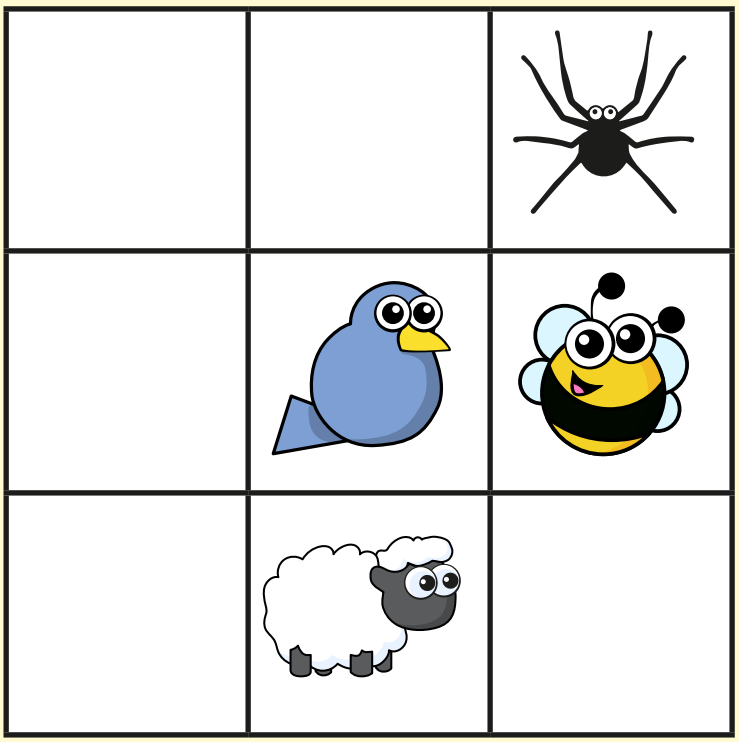

Use the words to complete the sentences.

above **below** **right** **left**

The bird is _____ the sheep.

The bird is to the _____ of the bee.

The bee is _____ the spider.

Draw a flower to the left of the sheep.

© White Rose Maths 2020

2

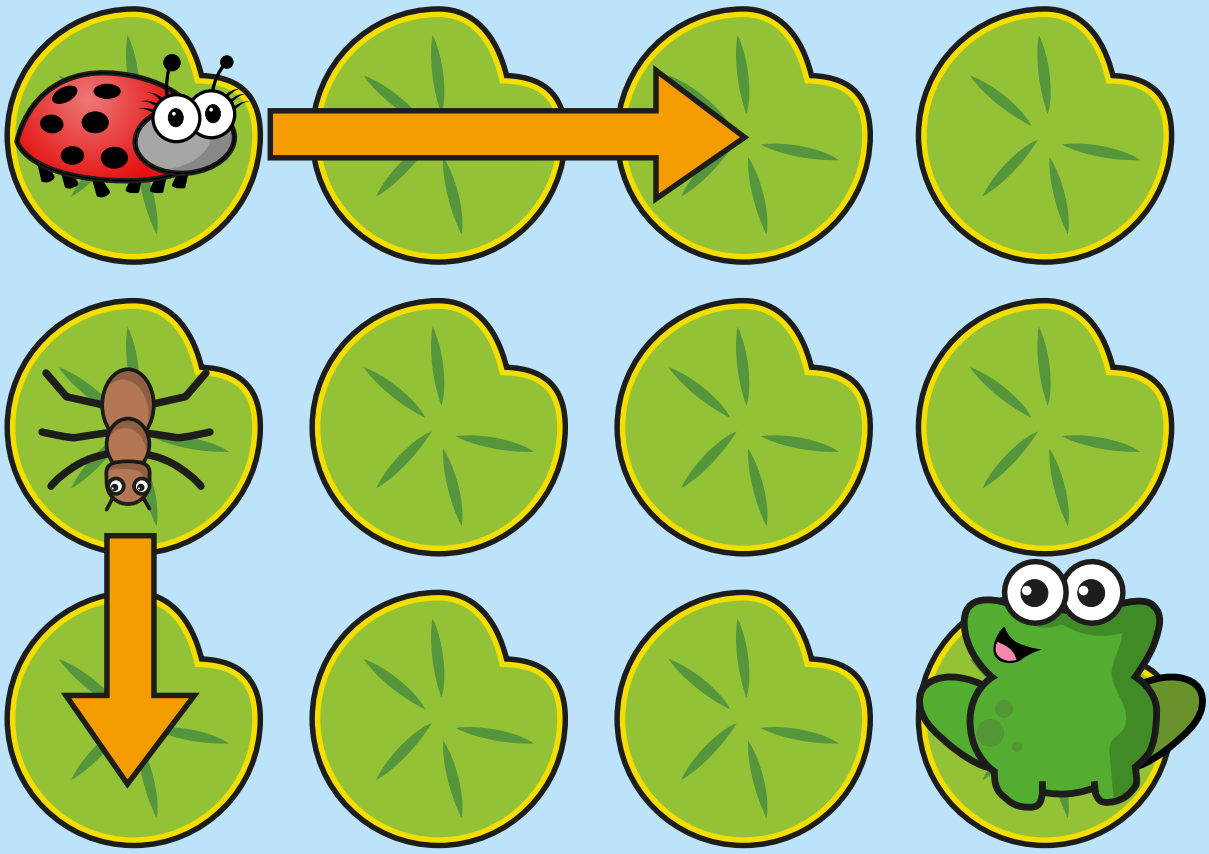

Complete the sentences.

The ladybird moves ☐ lilypads to the right.

The ant moves 1 lilypad _____

The frog moves 2 lilypads to the left.

Draw an **x** to show where the frog is now.

© White Rose Maths 2020

3

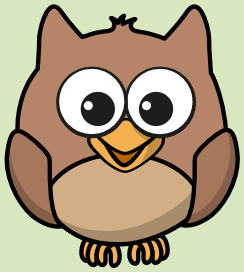

Here is an owl.

The owl makes a quarter turn clockwise.

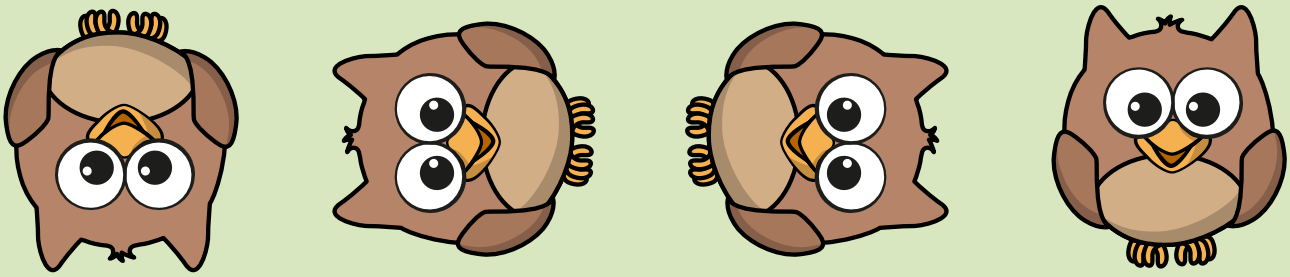

Circle the image of the owl now.

Which turn could the owl make to get back to the start?

half turn ☐

quarter turn clockwise ☐

quarter turn anticlockwise ☐

three-quarter turn clockwise ☐

© White Rose Maths 2020

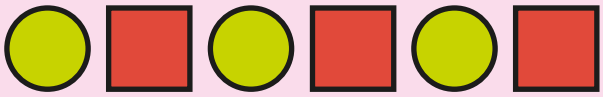

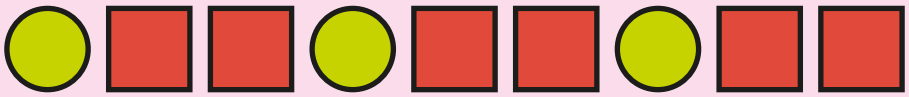

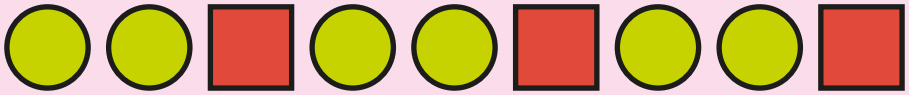

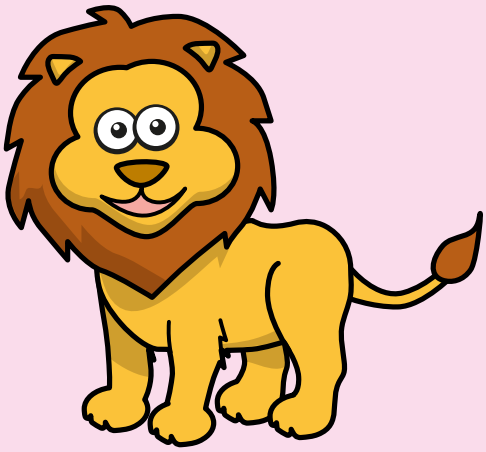

4 Draw the next two shapes in the patterns.

© White Rose Maths 2020

Answers

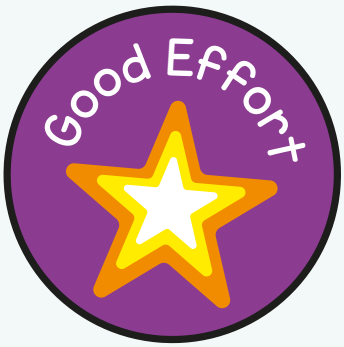

1. The bird is **above** the sheep.
   The bird is to the **left** of the bee.
   The bee is **below** the spider.

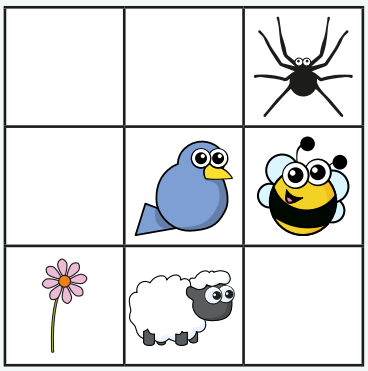

2.

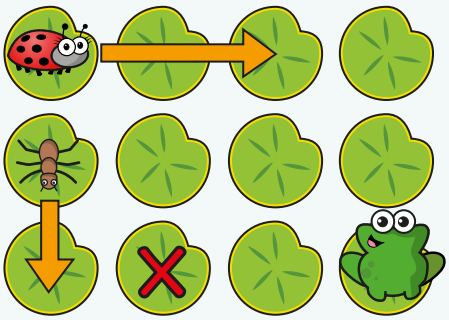

The ladybird moves **2** lilypads to the right.
   The ant moves 1 lilypad **down**.

3. 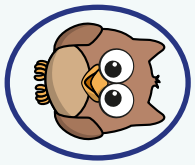

   quarter turn anticlockwise ☑
   three-quarter turn clockwise ☑

4. 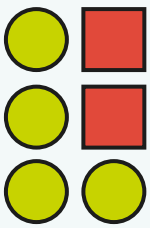

© White Rose Maths 2020