1 MONEY

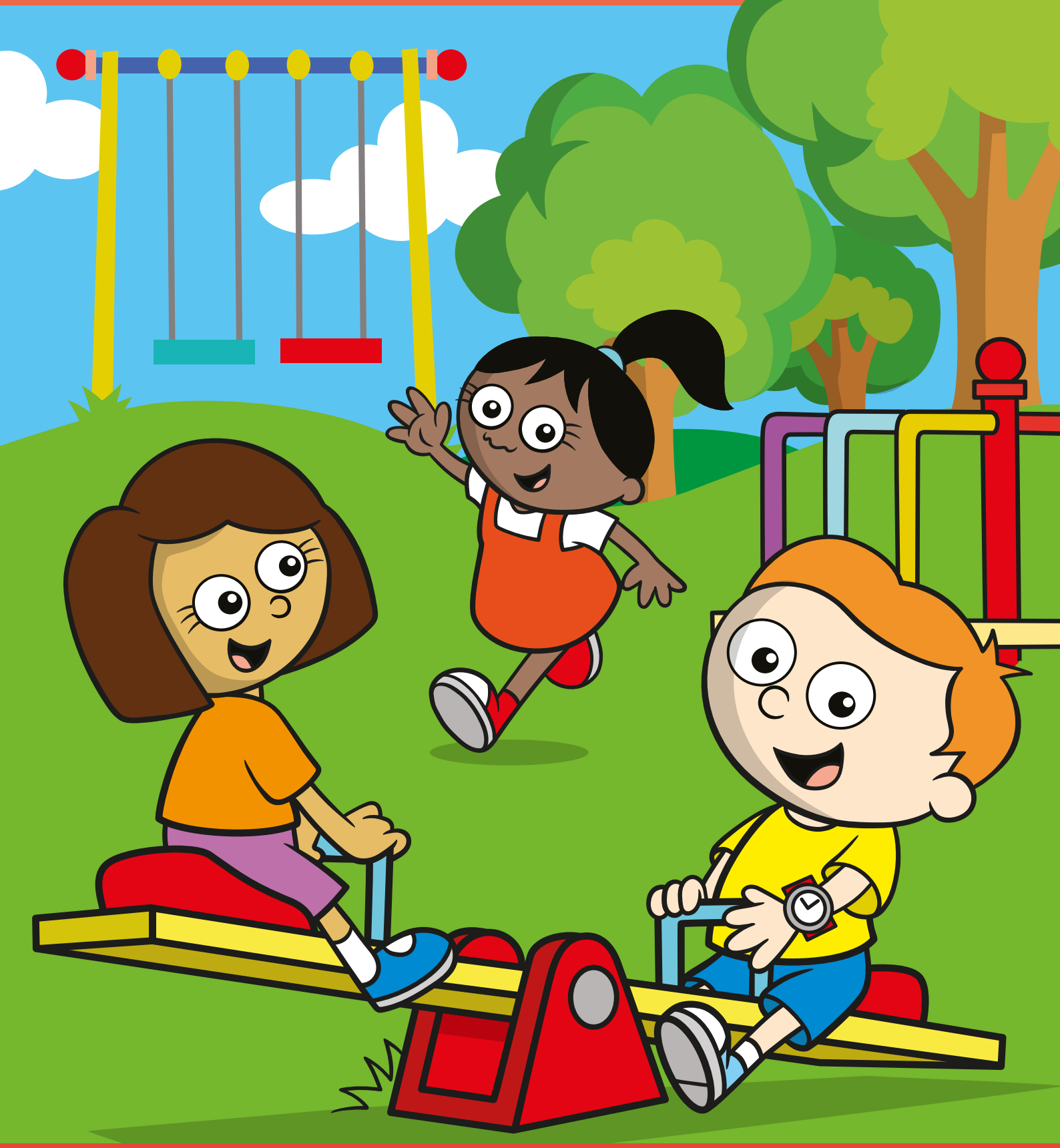

From White Rose Maths schemes for Year 1 Summer Term

BLOCK 5 - MONEY

1 Match the coins to their value.

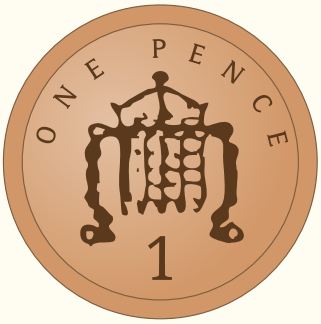

1p

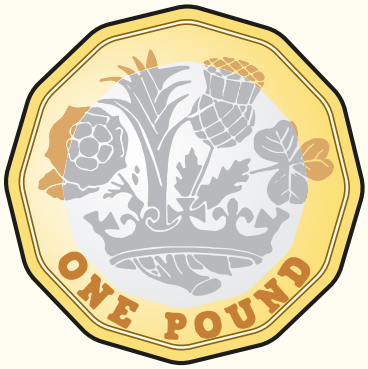

10p

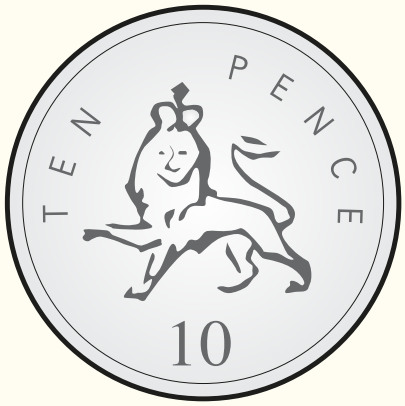

£1

© White Rose Maths 2020

2 Tick the coin that is in the wrong place.

pence

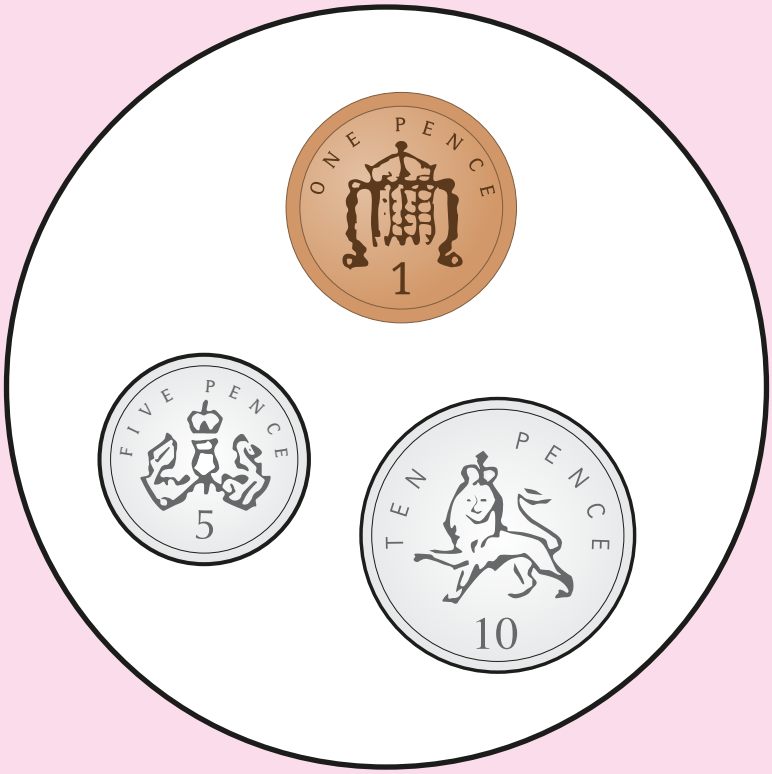

pounds

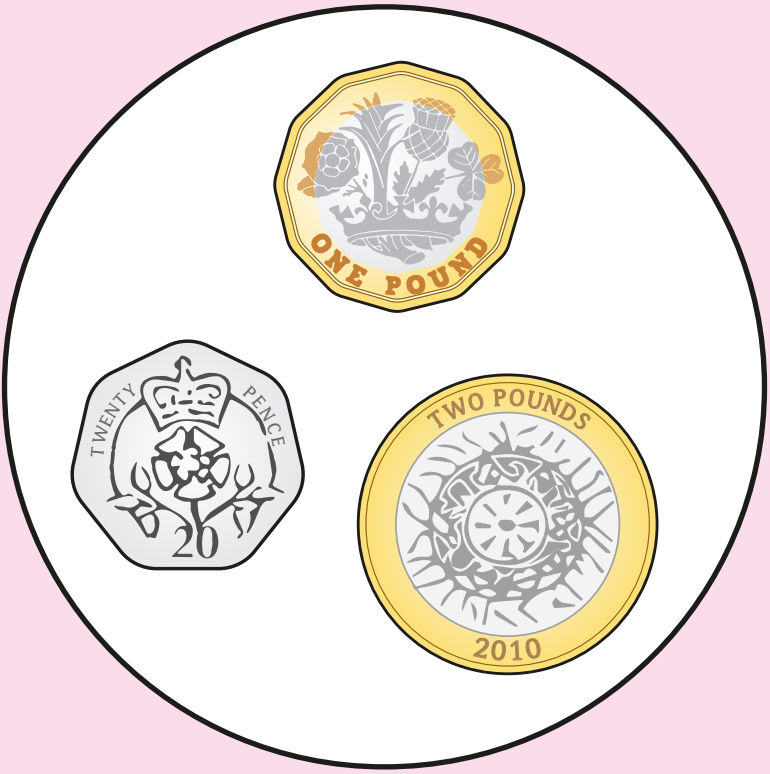

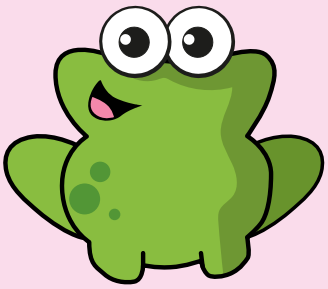

© White Rose Maths 2020

3

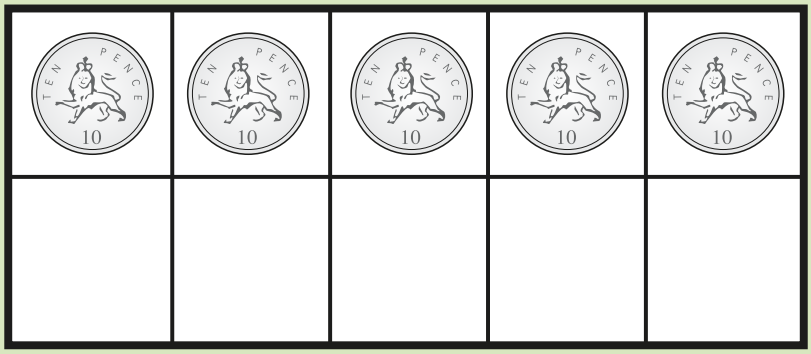

Circle the coin that is equal to the amount on the ten frame.

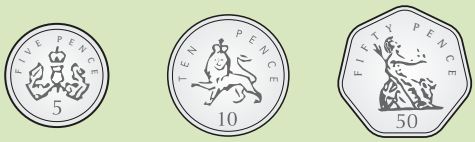

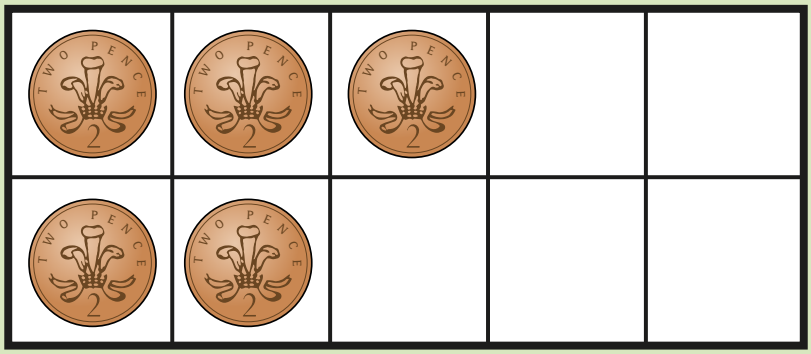

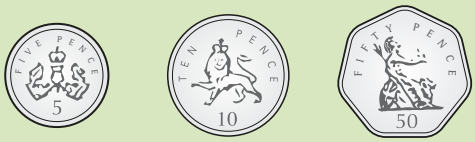

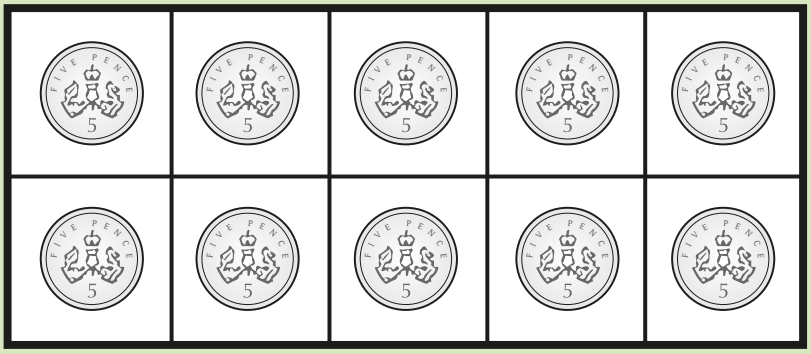

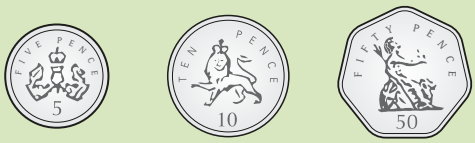

© White Rose Maths 2020

4 Write <, > or = to compare the amounts.

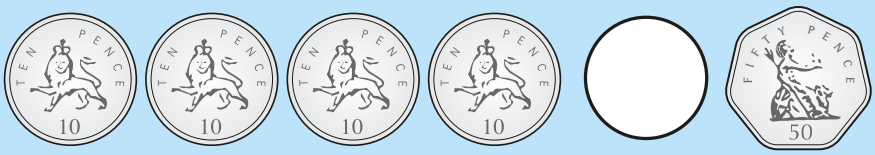

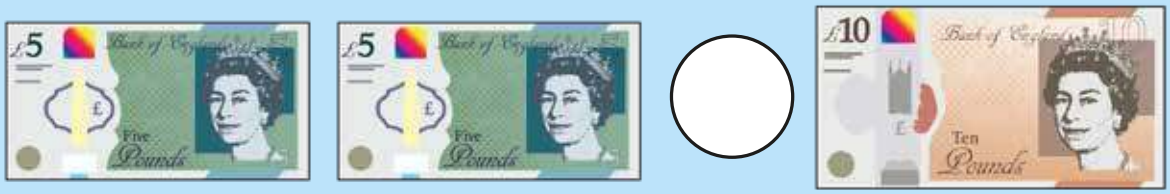

5 Complete the sentences.

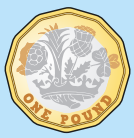

is equal to ☐ 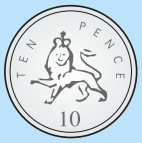

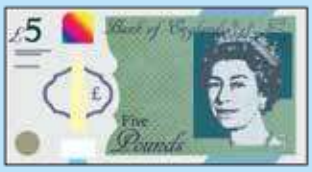

coins.

is equal to ☐ 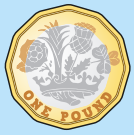

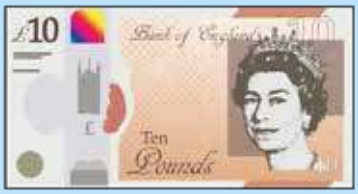

coins.

is equal to ☐ 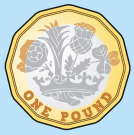

coins.

© White Rose Maths 2020

6 How many ways can you make 20p using only silver coins?

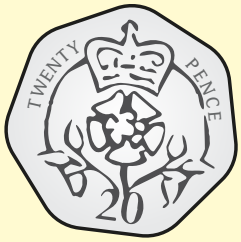

Use or draw coins to prove your answer.

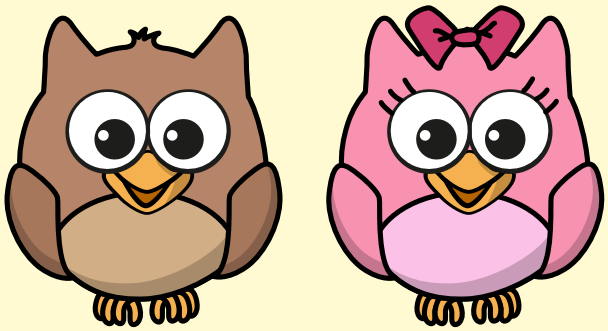

© White Rose Maths 2020

Answers

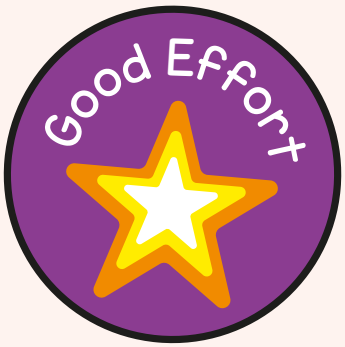

1

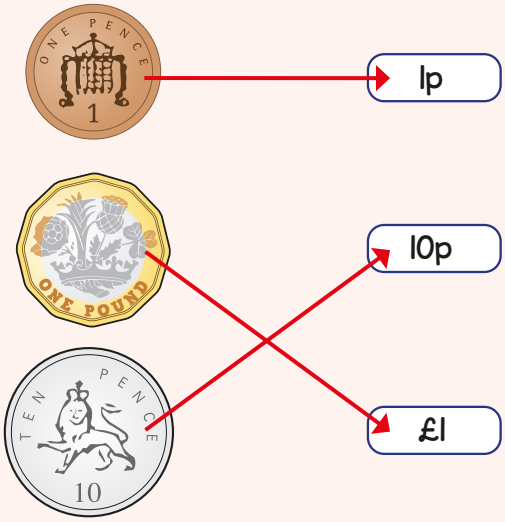

2

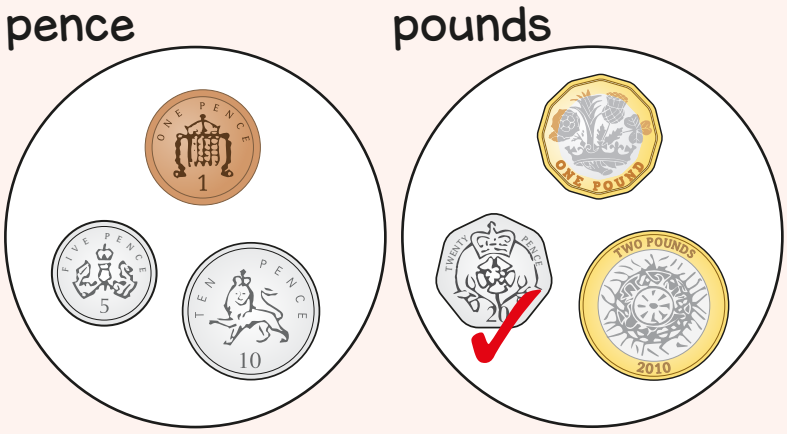

3

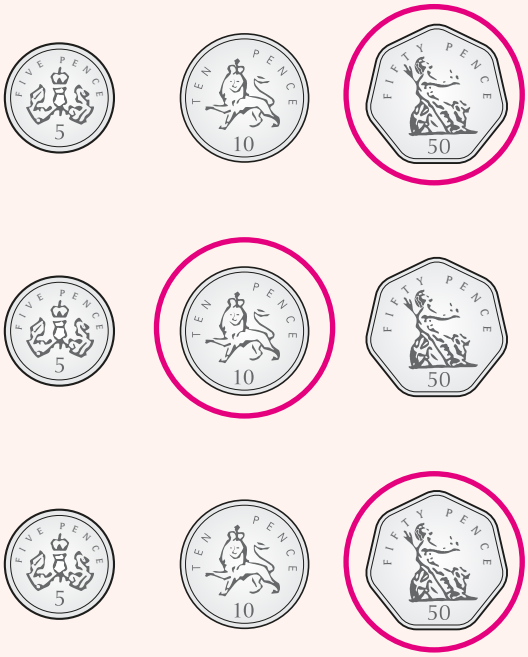

© White Rose Maths 2020

4

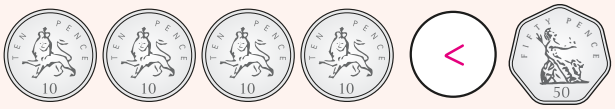

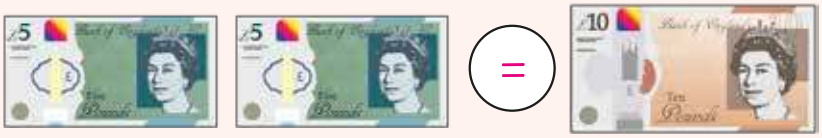

5

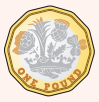

is equal to **10** 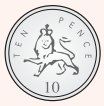

coins.

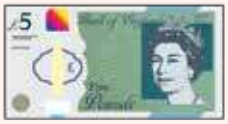

is equal to **5** 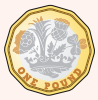

coins.

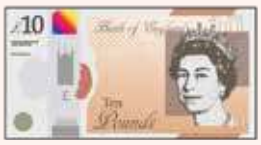

is equal to **10** 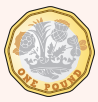

coins.

6

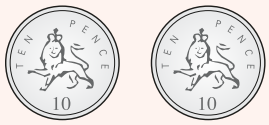

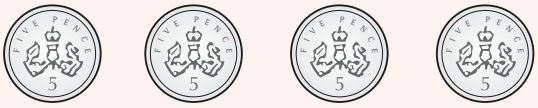

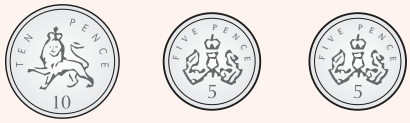

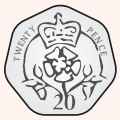

© White Rose Maths 2020