1 PLACE VALUE TO 100

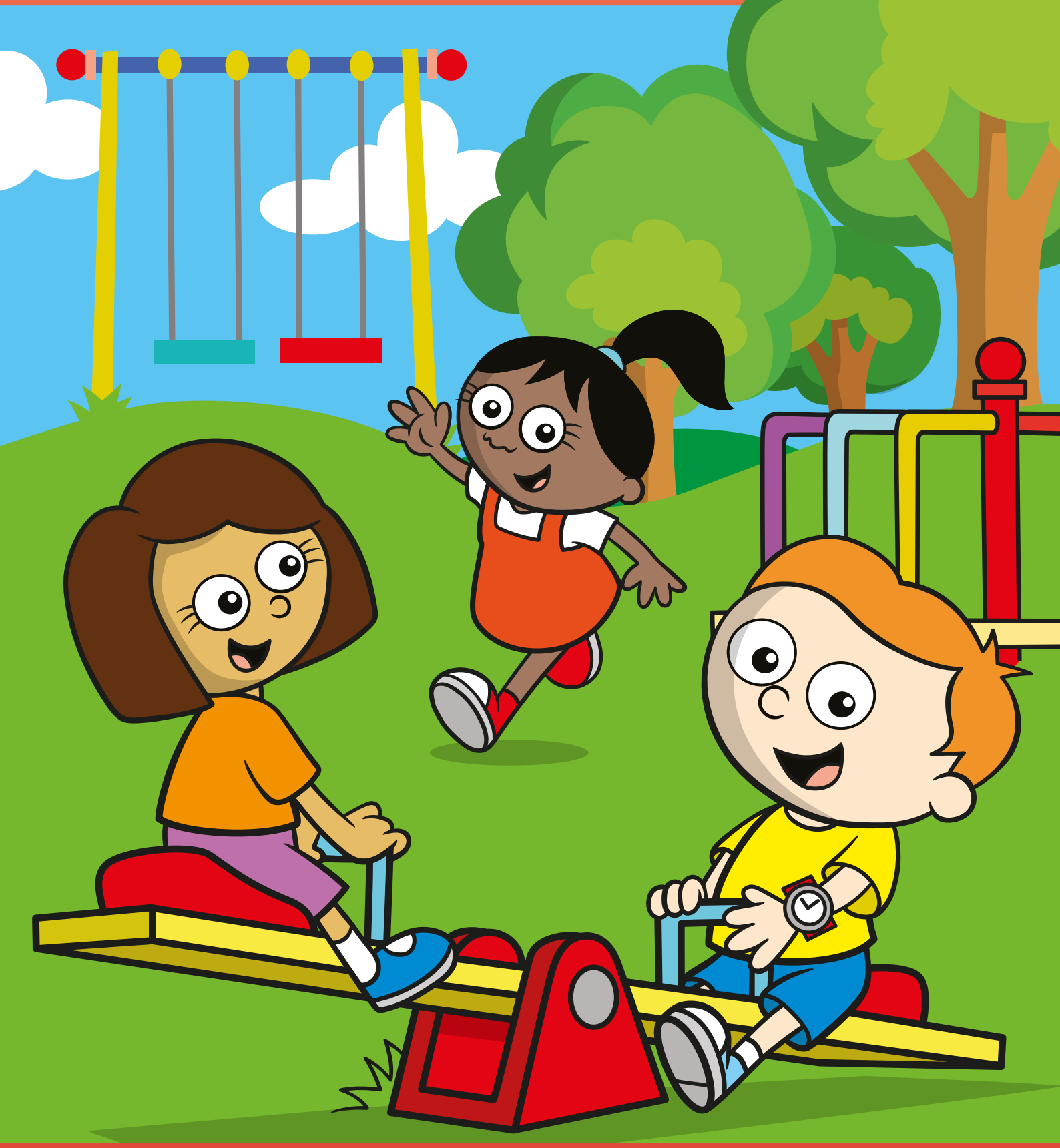

From White Rose Maths schemes for Year 1 Summer Term

BLOCK 4 - PLACE VALUE TO 100

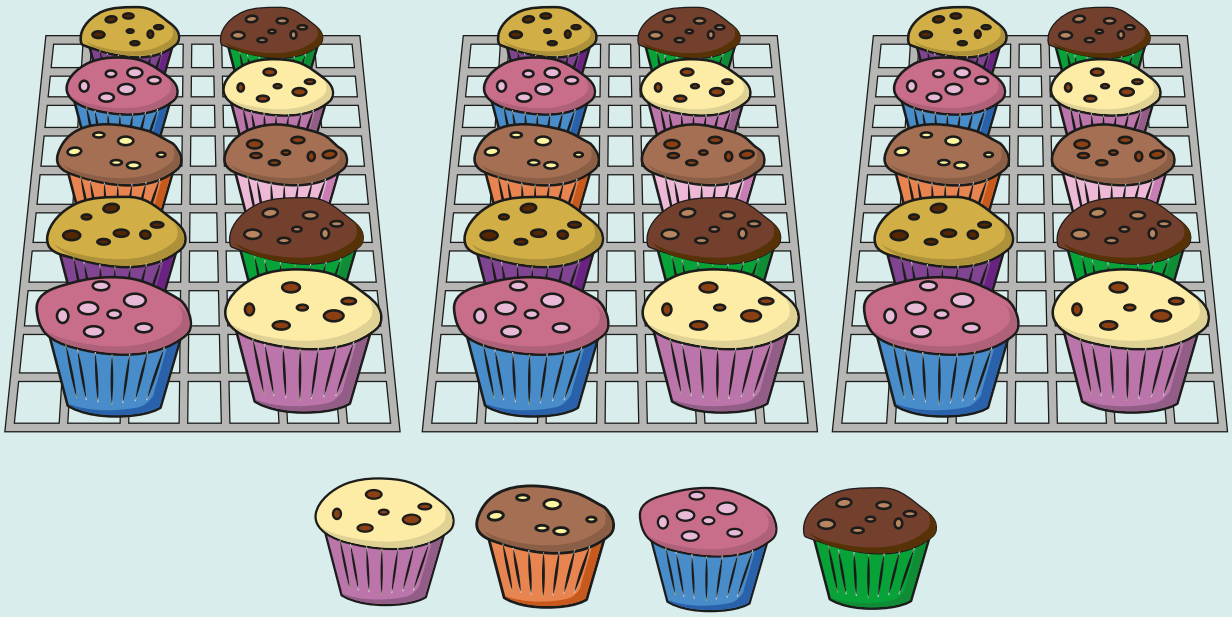

1 How many cakes are there?

There are ☐ cakes.

2 Complete the number tracks.

65	66	67	68			

83			86	87	88	89

© White Rose Maths 2020

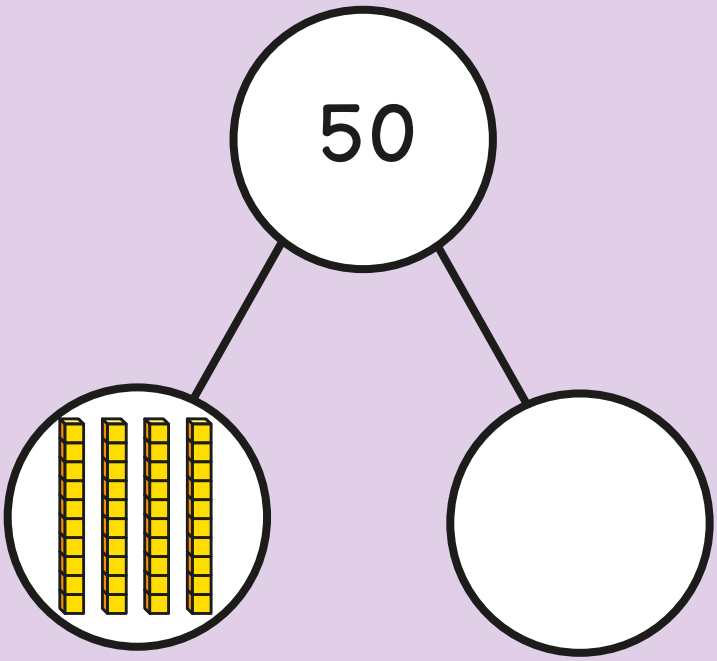

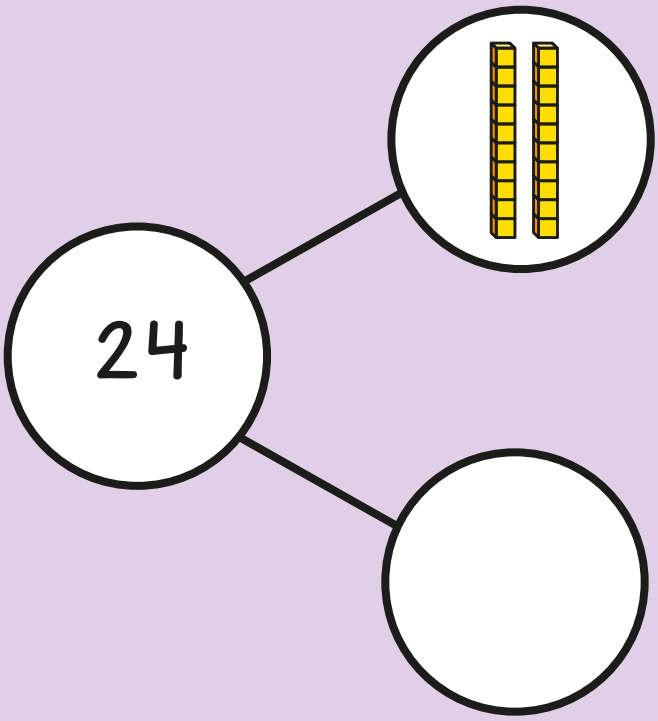

3 Complete the part-whole models.

© White Rose Maths 2020

4 Ben makes this number.

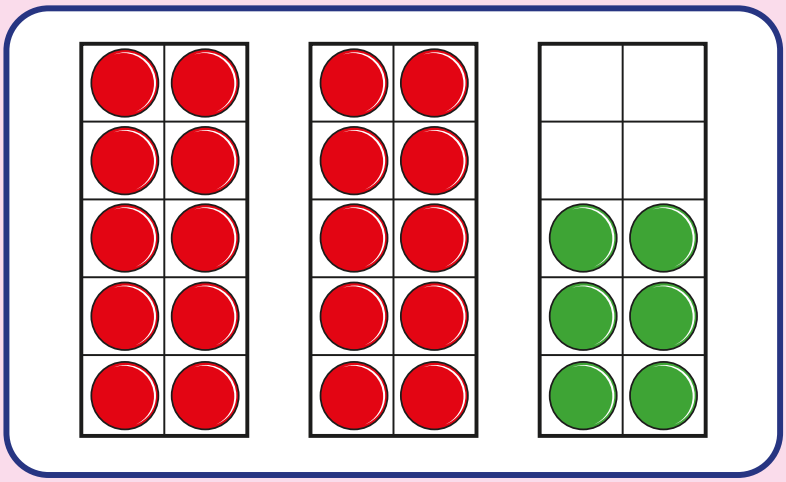

Kim makes this number.

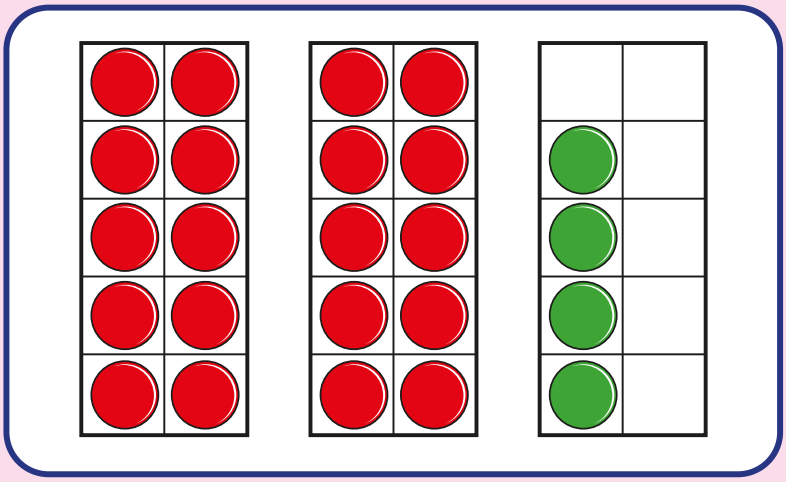

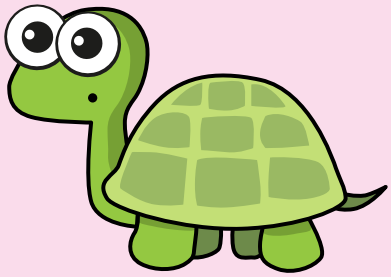

Who has made the greater number?

_____

© White Rose Maths 2020

5 Choose a phrase to complete each sentence.

less than **greater than** **equal to**

5 tens is _____ 49

37 is _____ 73

6 tens and 2 ones is _____ 62

6 Write <, > or = to compare the numbers.

7 ◯ **70**

65 ◯ **63**

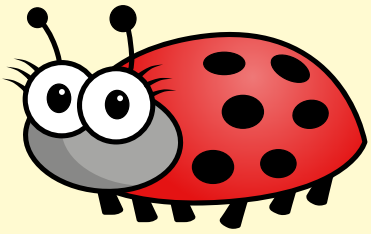

© White Rose Maths 2020

7 Write the numbers in order starting with the smallest.

60	16	66	6

8 Tick the picture that shows one more than 21

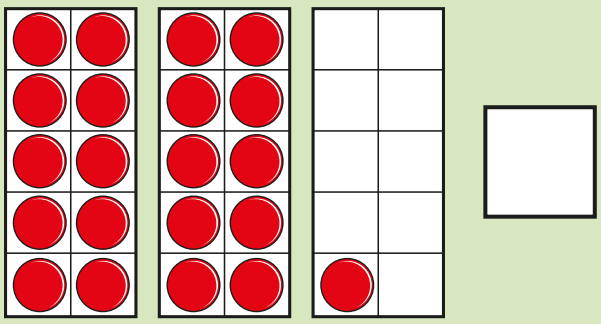

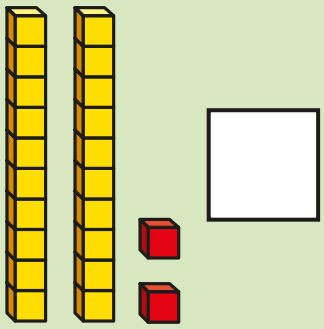

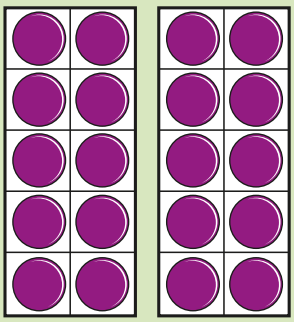

© White Rose Maths 2020

9

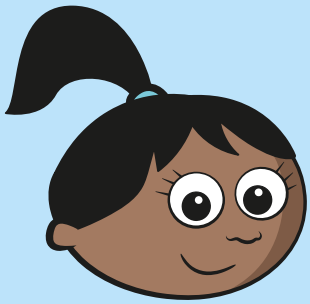

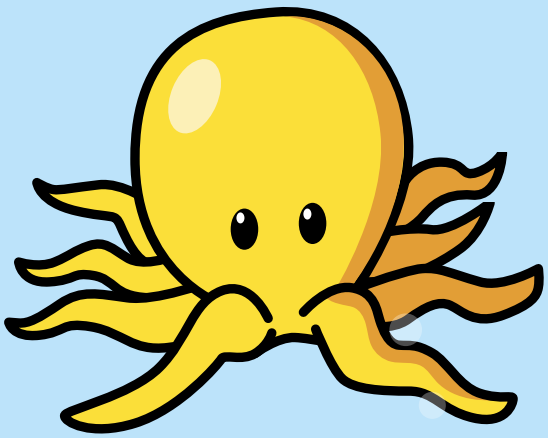

The missing number is greater than 79

Sam

$82 > \square$

What could the missing number be?

© White Rose Maths 2020

Answers

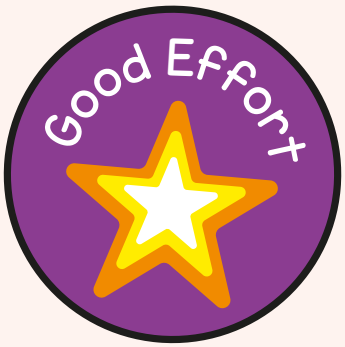

1. There are **34** cakes.

2.

65	66	67	68	69	70	71

83	84	85	86	87	88	89

3.

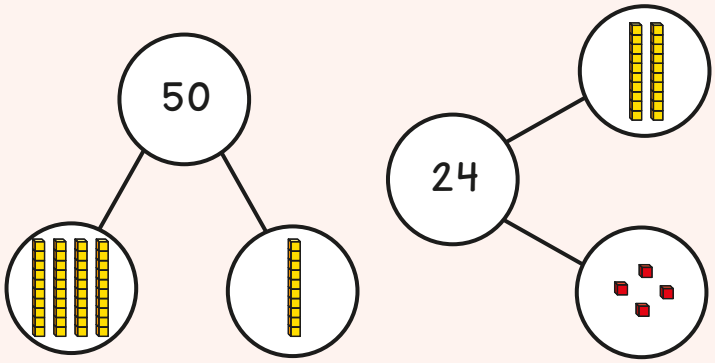

4. **Ben** has made the greater number.

5. 5 tens is **greater than** 49
   37 is **less than** 73
   6 tens and 2 ones is **equal to** 62

6. 7 < 70
   65 > 63

7. 6 | 16 | 60 | 66

8.

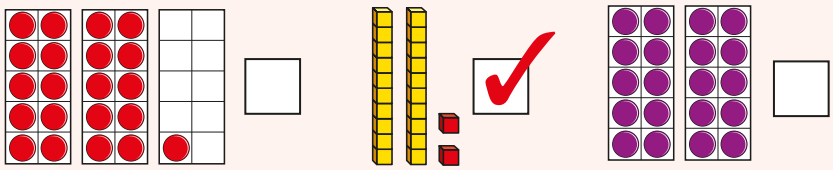

9. 82 > **80 or 81**

© White Rose Maths 2020