1 POSITION AND DIRECTION

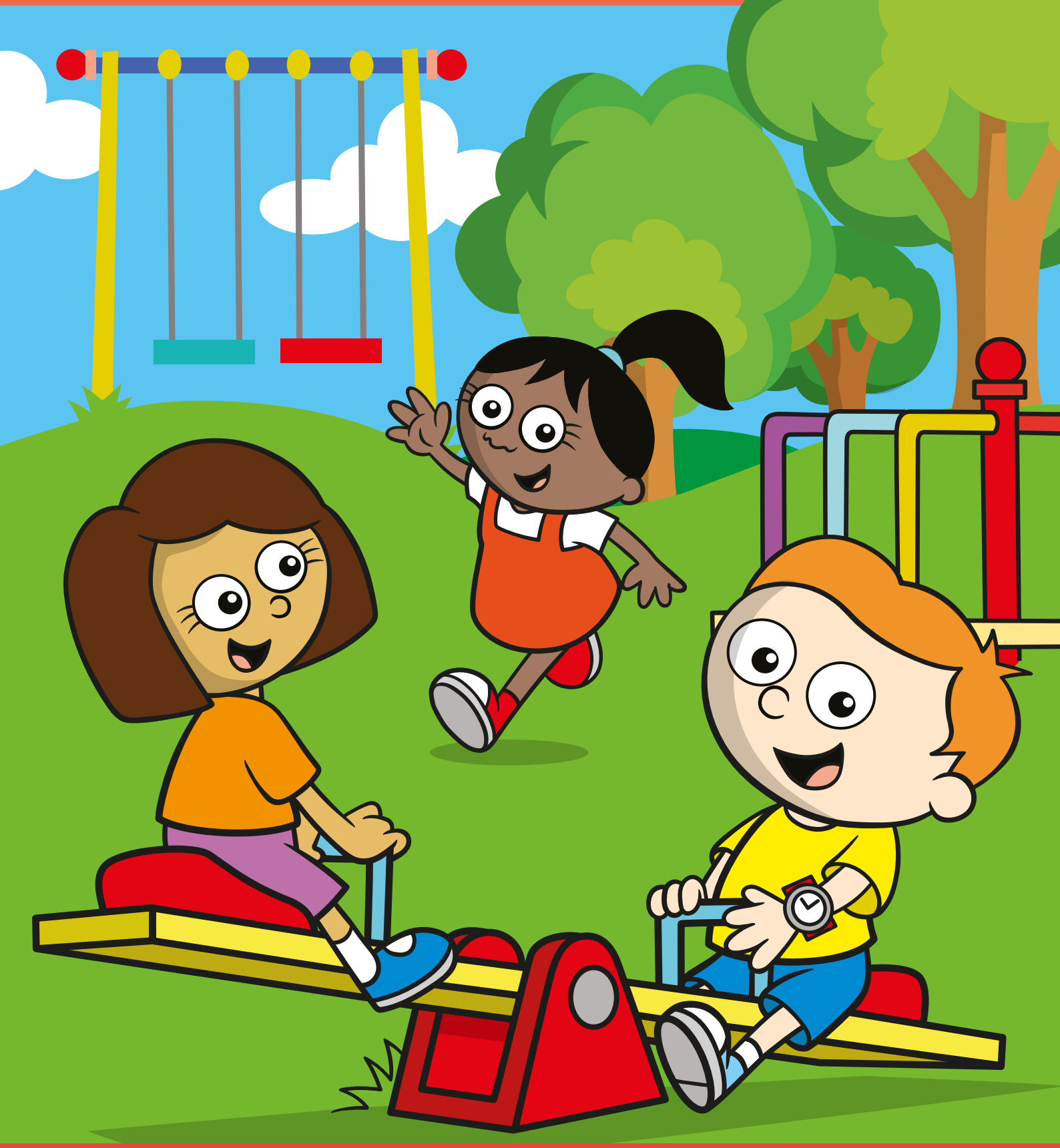

From White Rose Maths schemes for Year 1 Summer Term

BLOCK 3 - POSITION AND DIRECTION

1 Choose a word to complete the sentences.

quarter

half

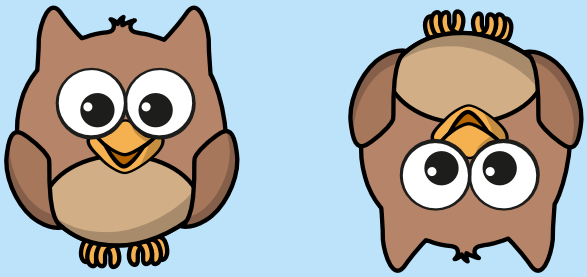

The owl has turned a _____ turn.

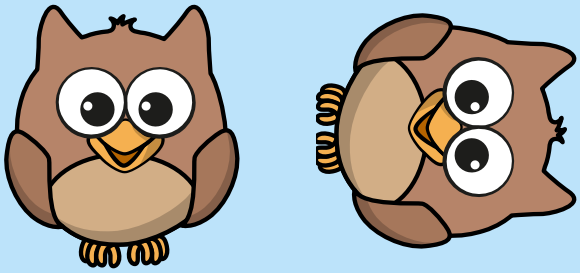

The owl has turned a _____ turn.

© White Rose Maths 2020

2 Complete the sentences.

Use the word bank to help you.

pear | apple | banana

left | right

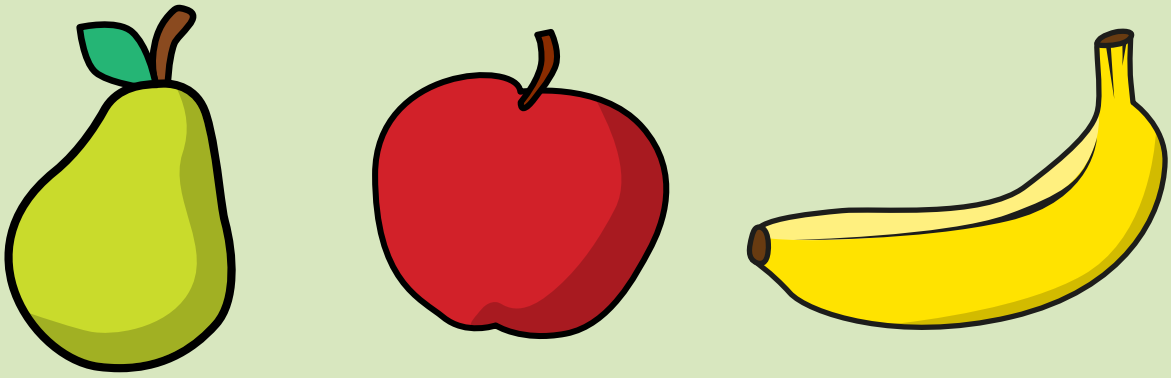

The apple is to the right of

the _____

The apple is to the _____ of

the banana.

© White Rose Maths 2020

3 Choose a word to complete the sentences.

above

below

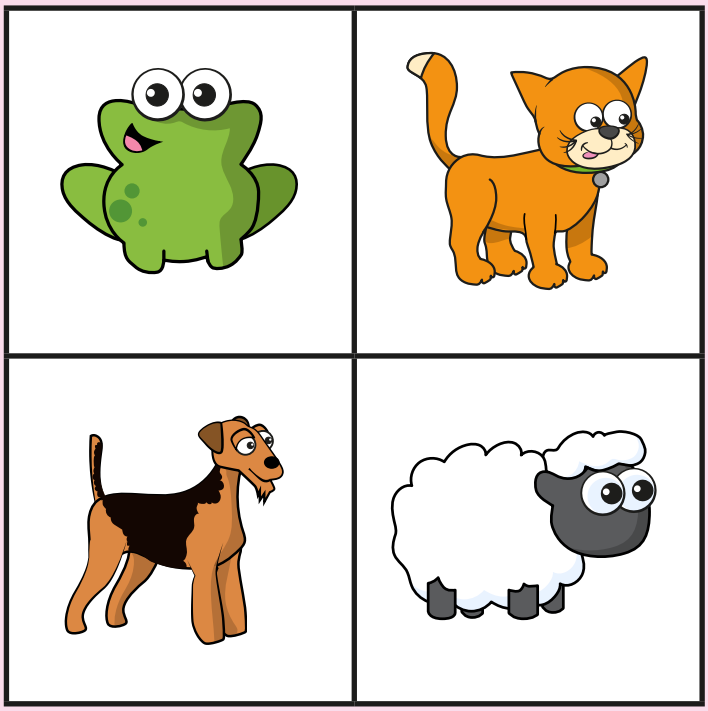

The sheep is _____ the cat.

The frog is _____ the dog.

© White Rose Maths 2020

4

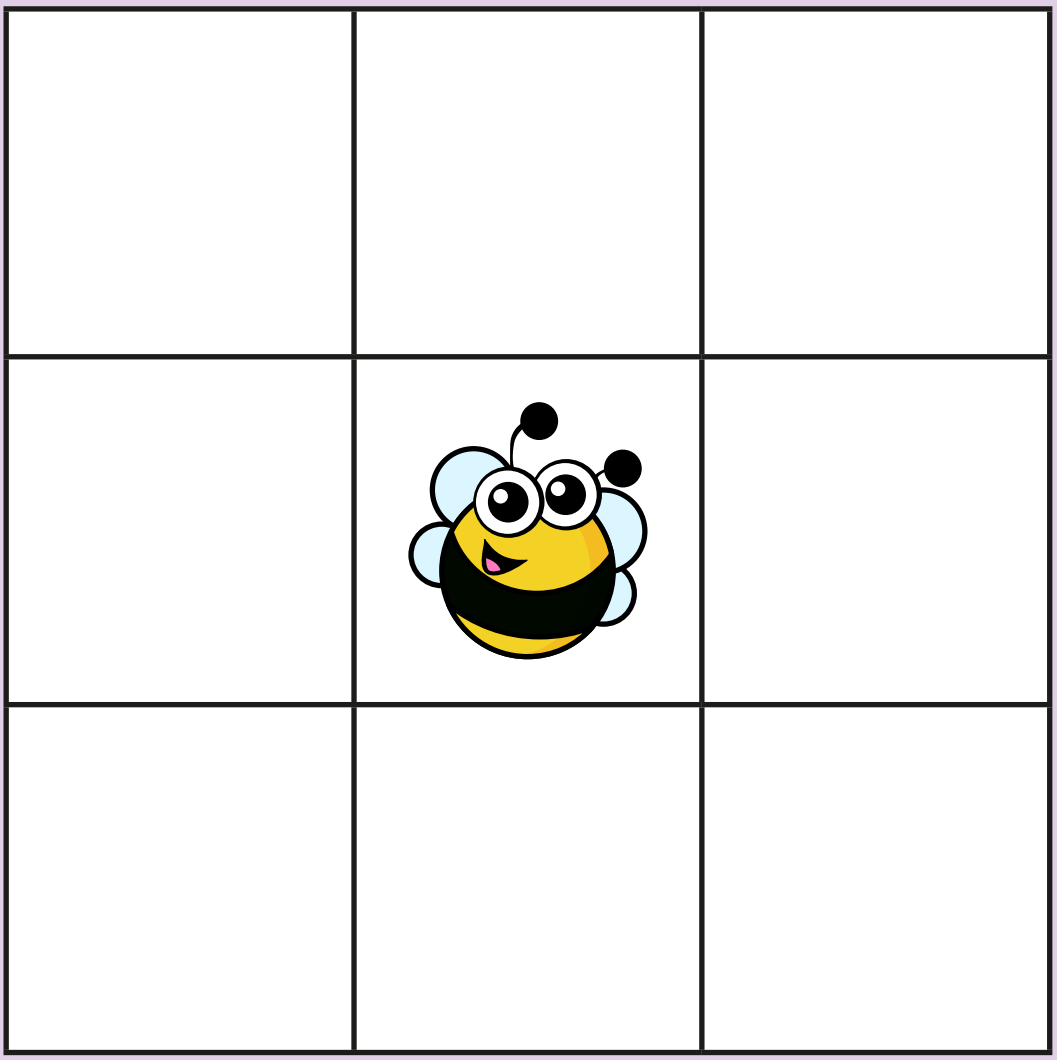

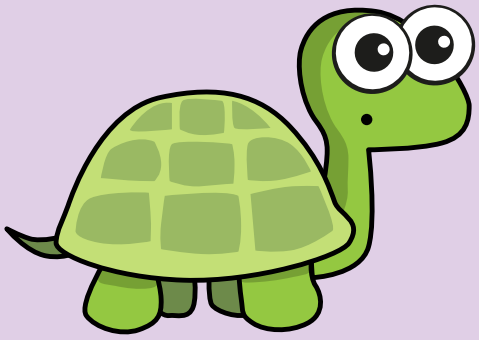

Draw a flower below the bee.

Draw a sun to the left of the bee.

© White Rose Maths 2020

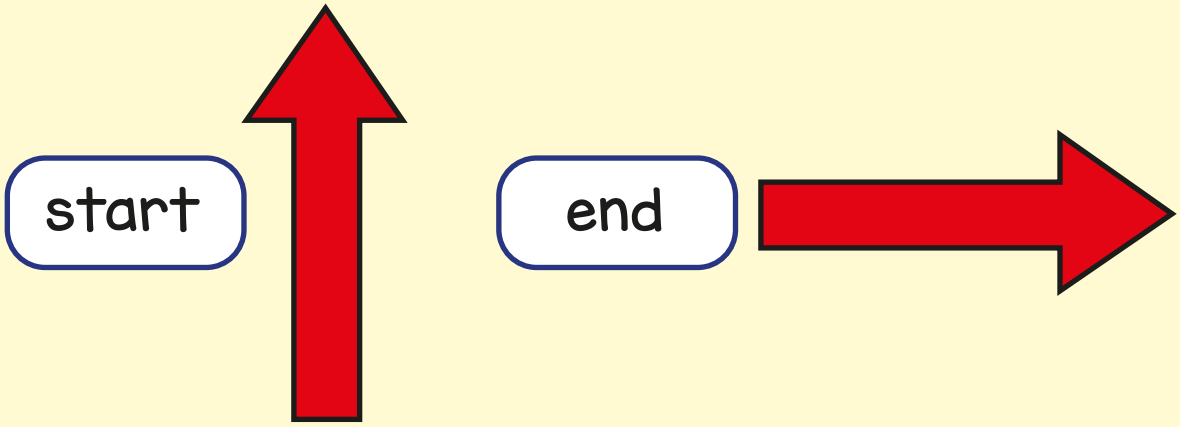

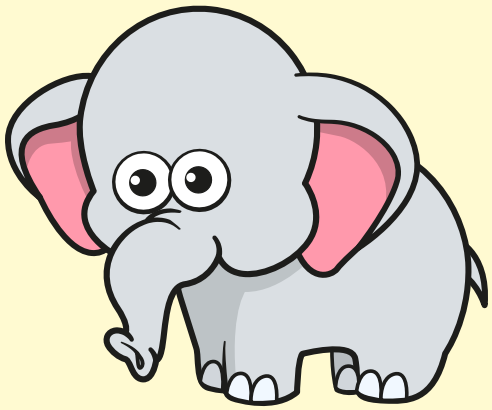

5 Here is an arrow at the start and end of a turn.

What turn could the arrow have made?
Tick your answer.

quarter turn ☐

half turn ☐

three-quarter turn ☐

© White Rose Maths 2020

Answers

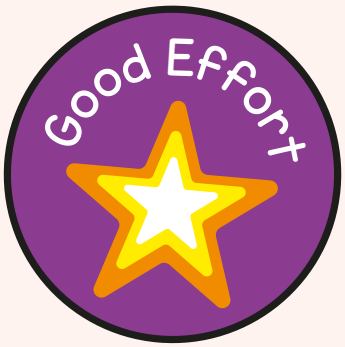

1. The owl has turned a **half** turn.
   The owl has turned a **quarter** turn.

2. The apple is to the right of the **pear**.
   The apple is to the **left** of the banana.

3. The sheep is **below** the cat.
   The frog is **above** the dog.

4. 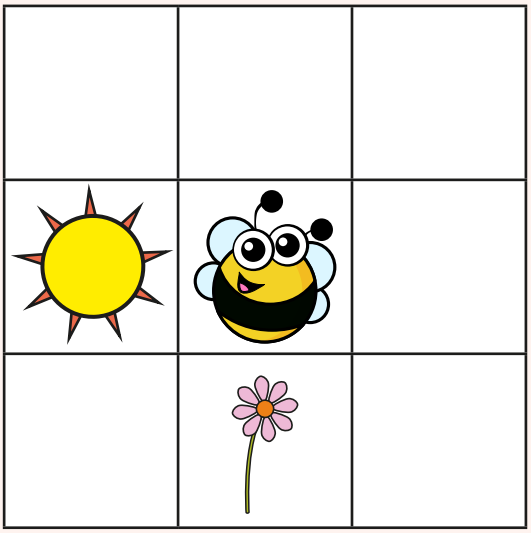

5.

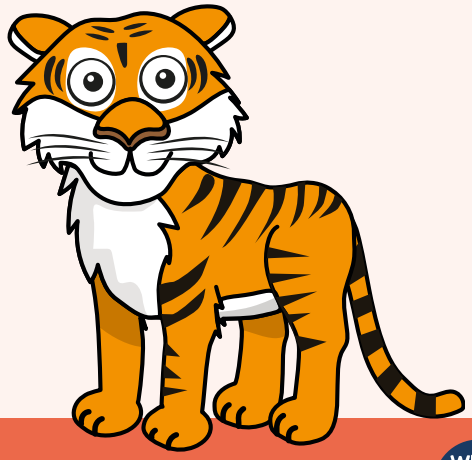

quarter turn ☑
   half turn ☐
   three-quarter turn ☑

© White Rose Maths 2020