1 FRACTIONS

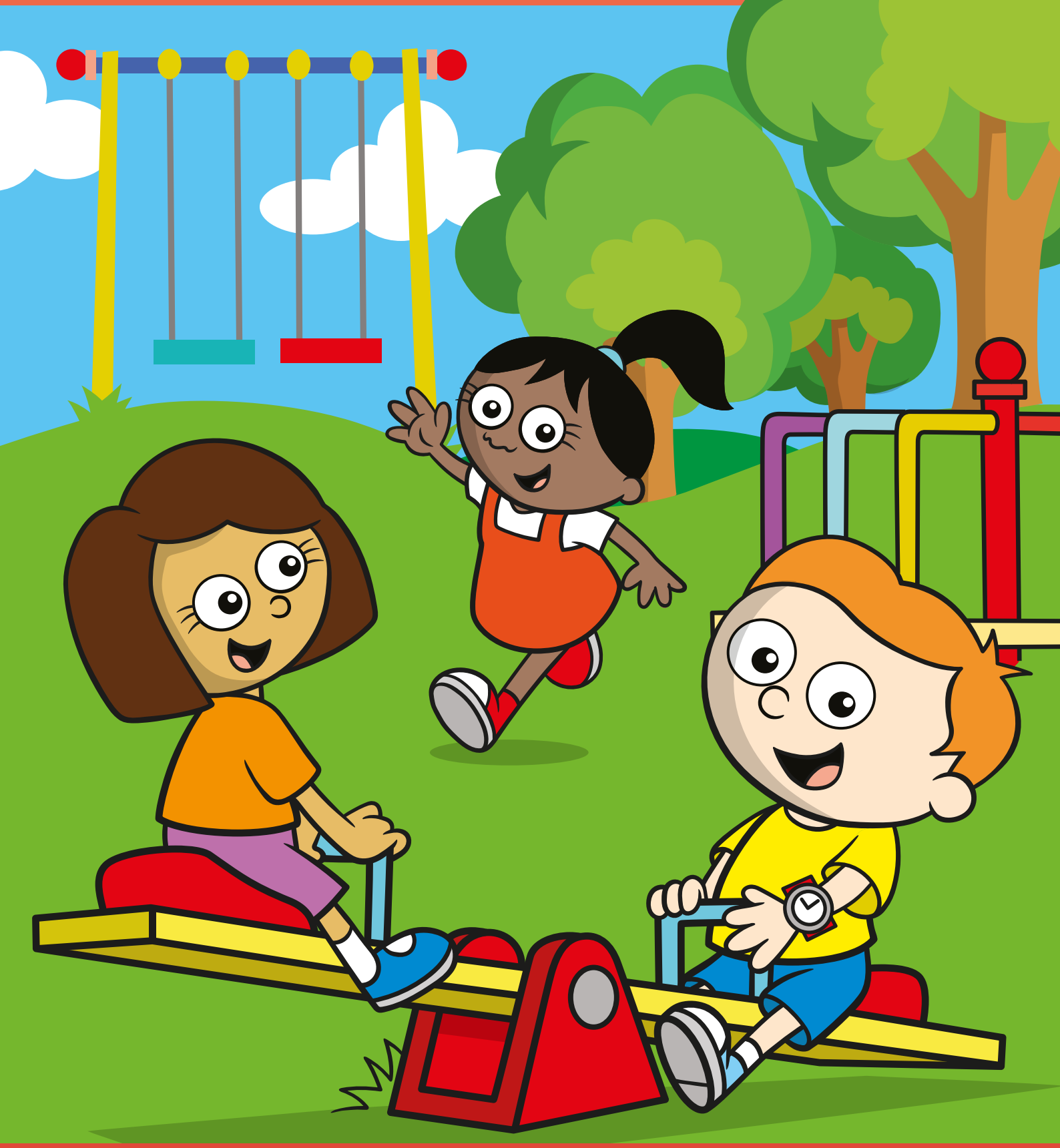

From White Rose Maths schemes for Year 1 Summer Term

BLOCK 2 - FRACTIONS

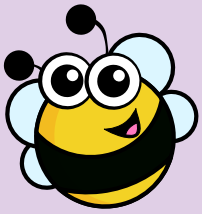

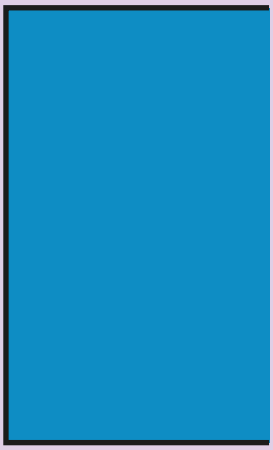

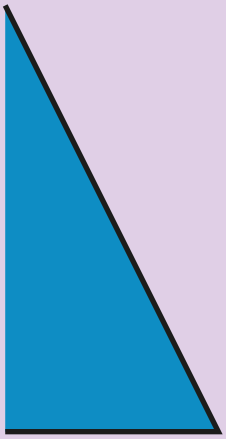

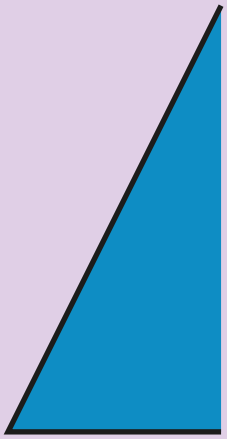

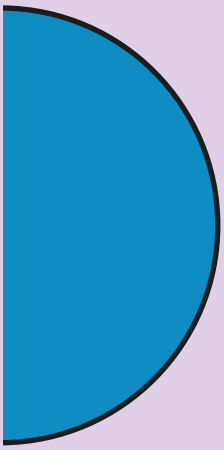

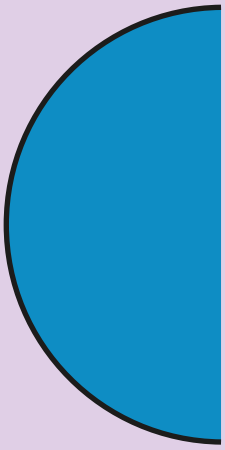

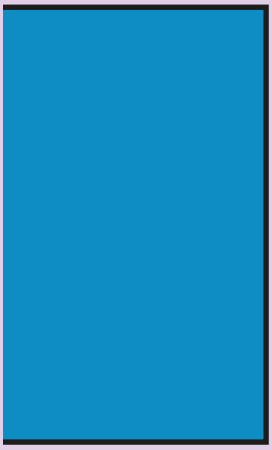

1 Match the halves to make wholes.

© White Rose Maths 2020

2 Circle half the ladybirds.

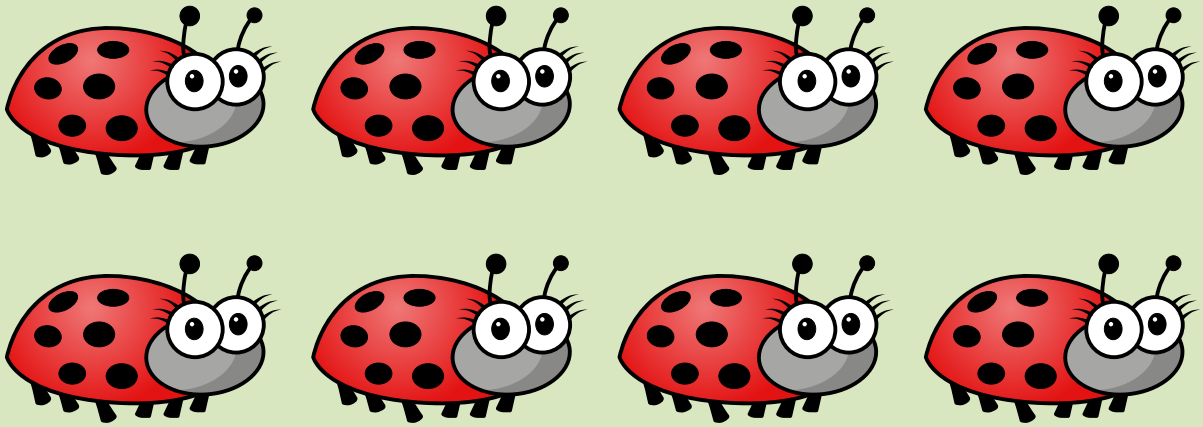

Circle one quarter of the ladybirds.

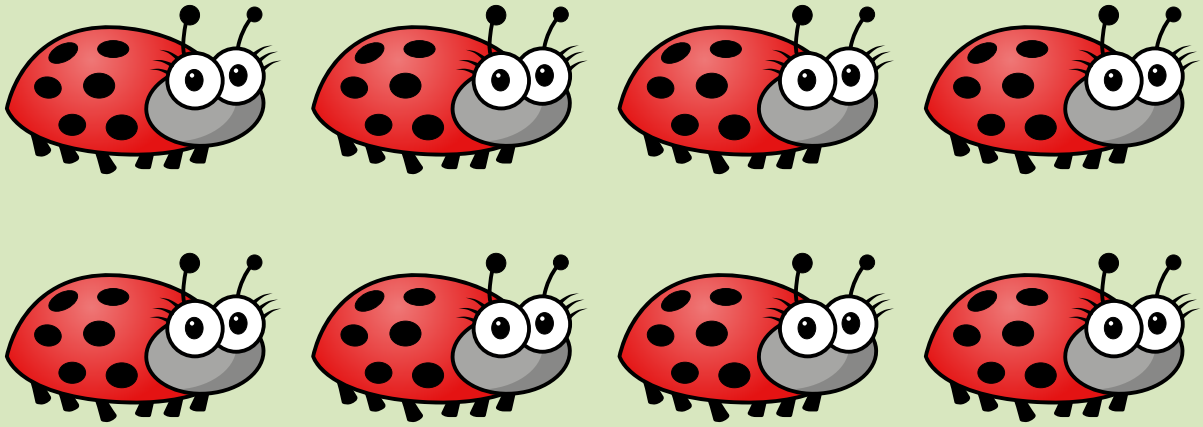

© White Rose Maths 2020

3 Complete the sentences.

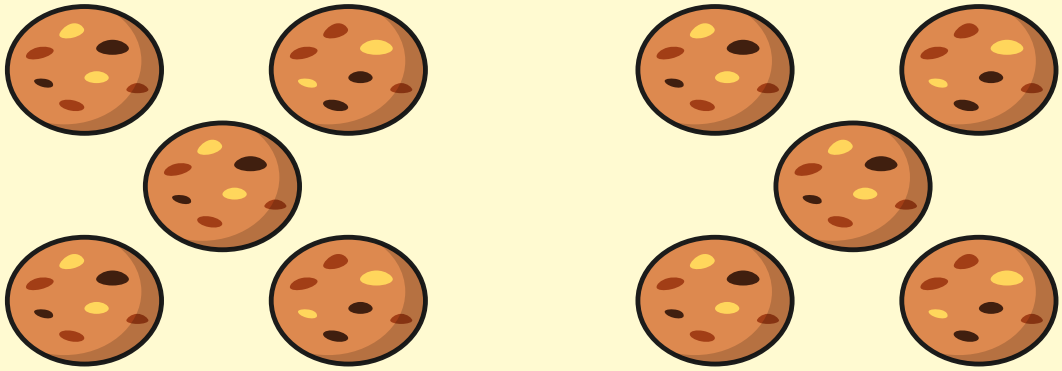

Half of ten is ☐

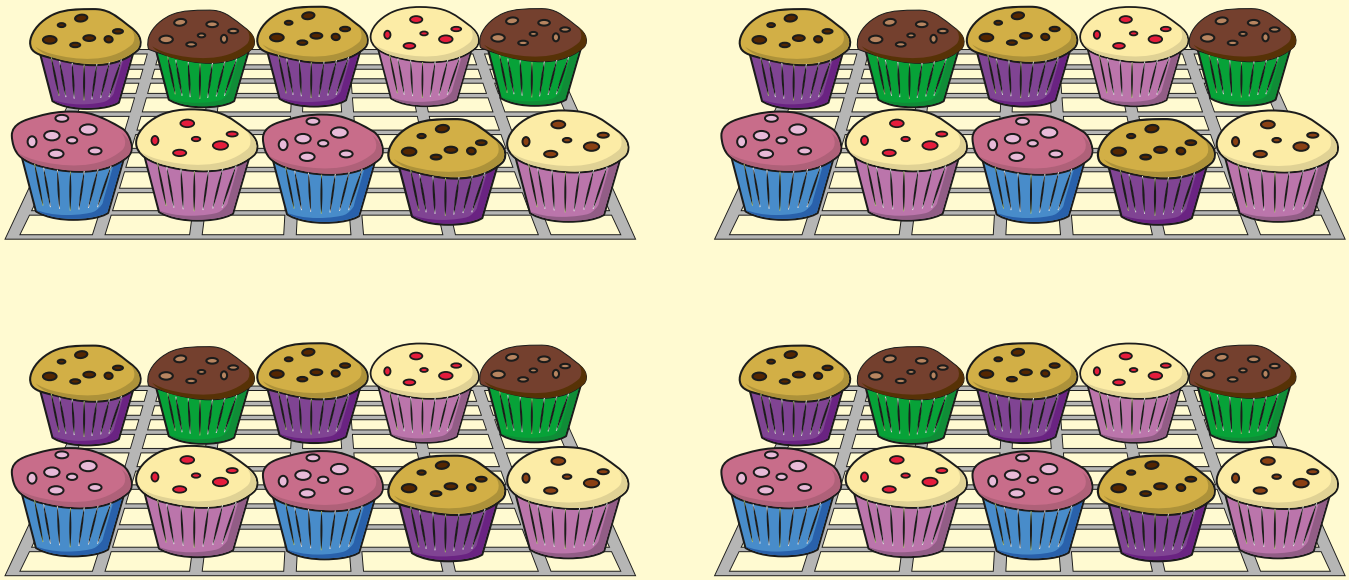

There are ☐ cupcakes altogether.

A quarter of ☐ is ☐

© White Rose Maths 2020

4 Colour half of the shape.

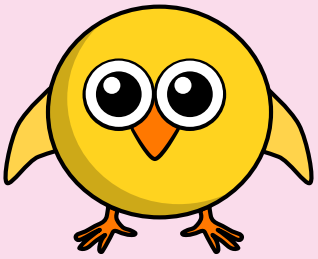

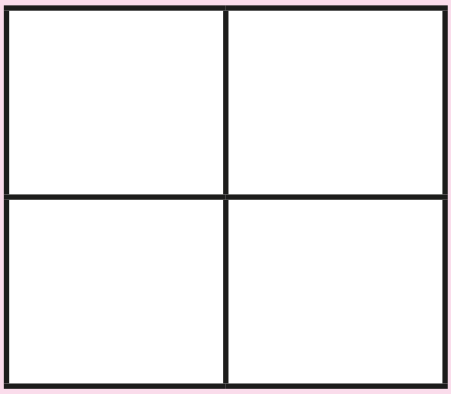

Find four more ways to colour half of the shape.

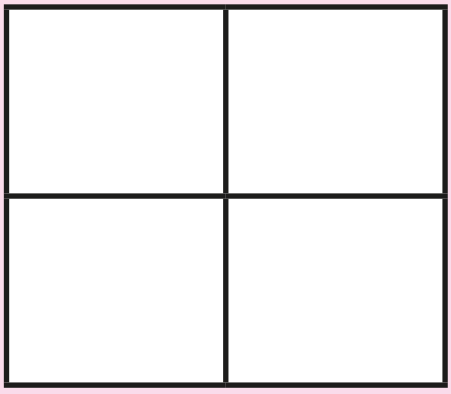

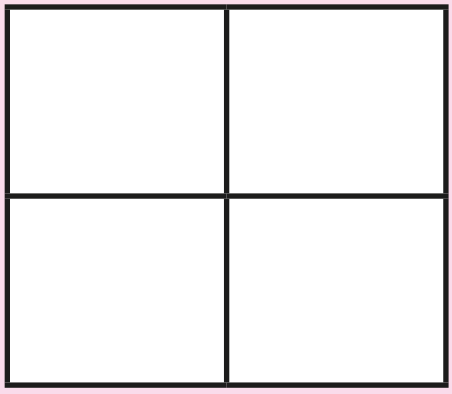

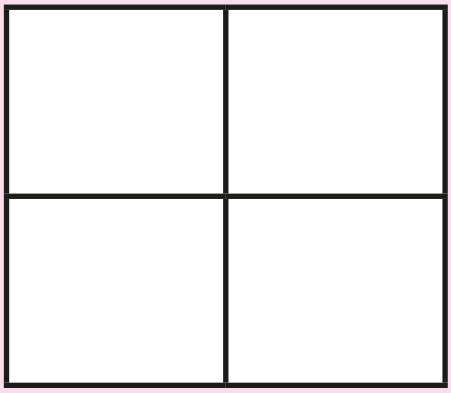

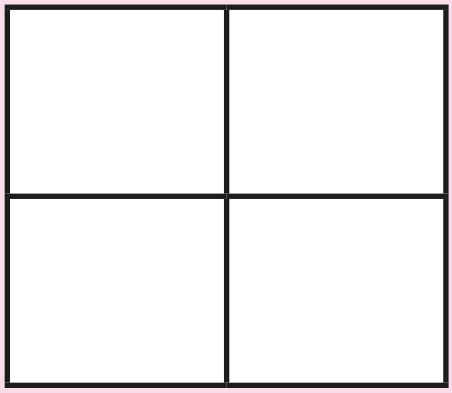

© White Rose Maths 2020

5 Tick the shapes that show a half.

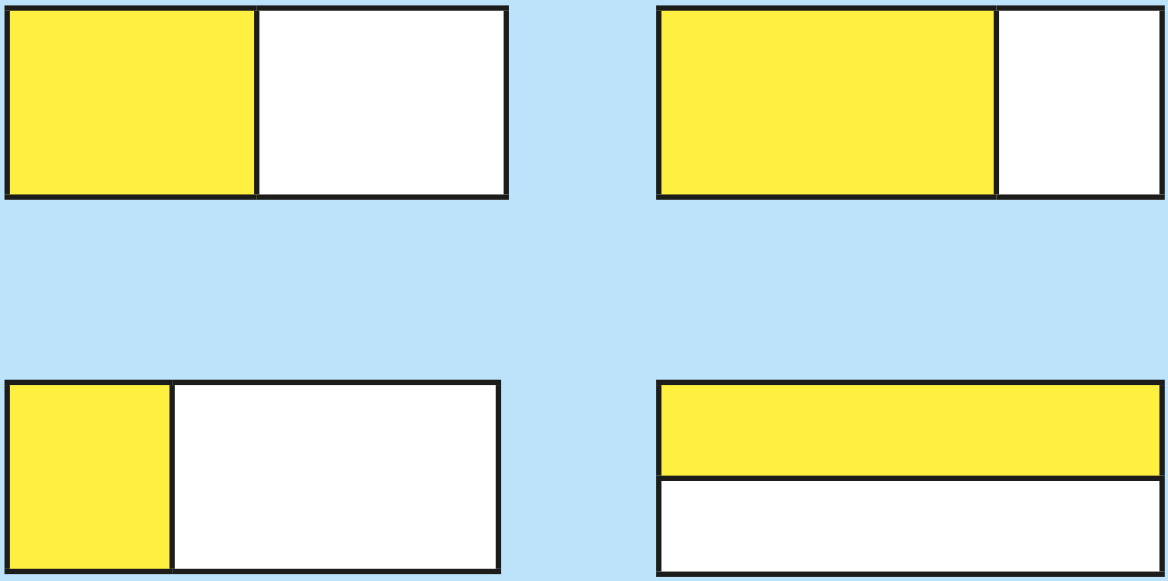

6 This is half of Kim's sweets.

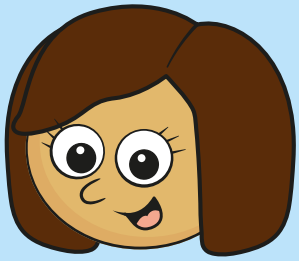

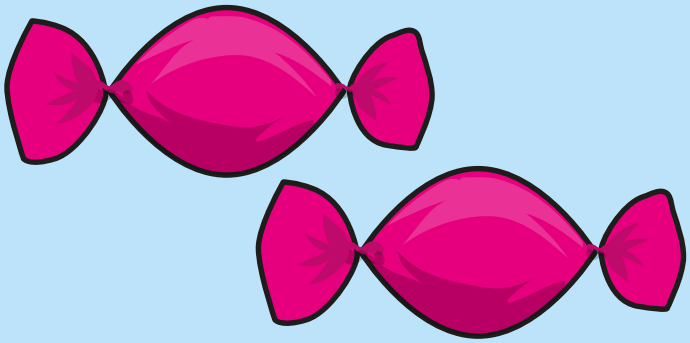

How many sweets does Kim have altogether?

☐ sweets

© White Rose Maths 2020

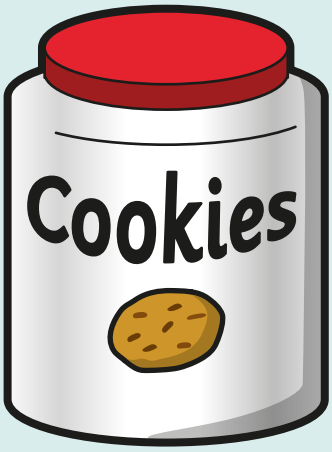

7 Mo has a full jar of cookies.

He eats half the cookies.

He has 6 cookies left.

How many cookies were in the full jar?

© White Rose Maths 2020

Answers

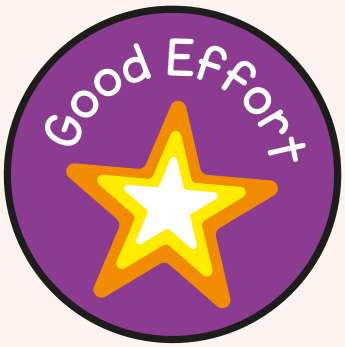

1

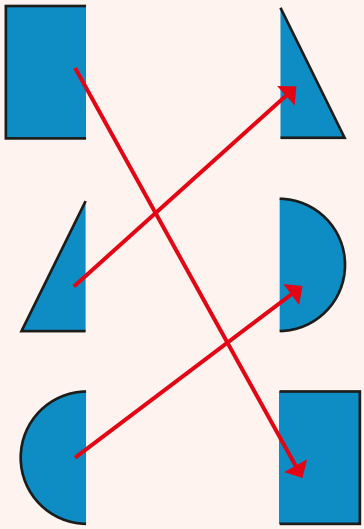

2 Any 4 ladybirds circled.

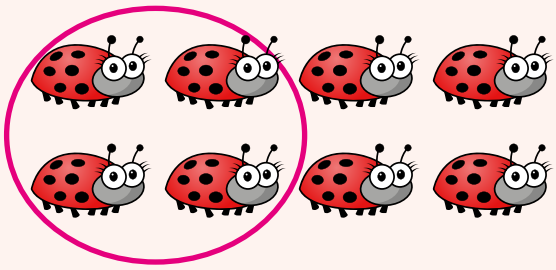

Any 2 ladybirds circled.

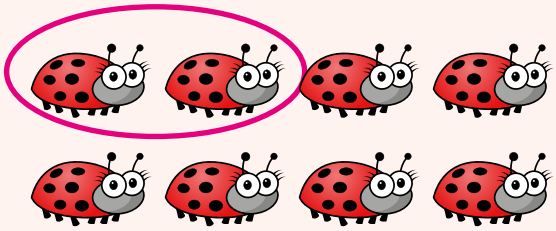

3 Half of 10 is **5**

There are **40** cupcakes altogether.

A quarter of **40** is **10**

© White Rose Maths 2020

4

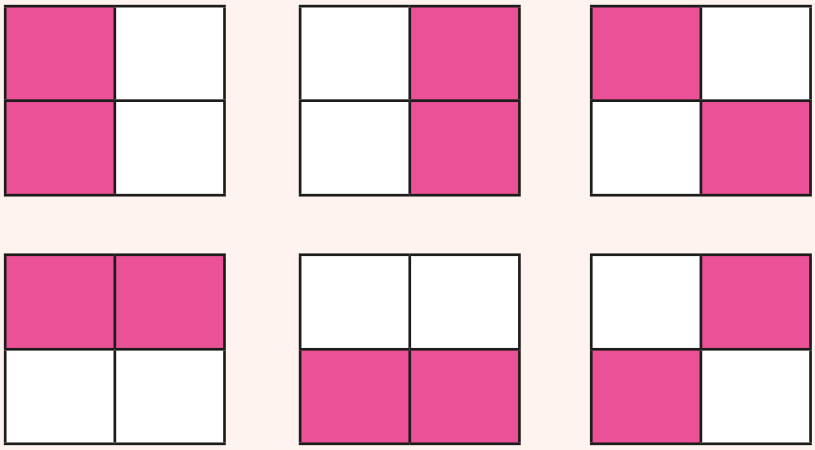

5

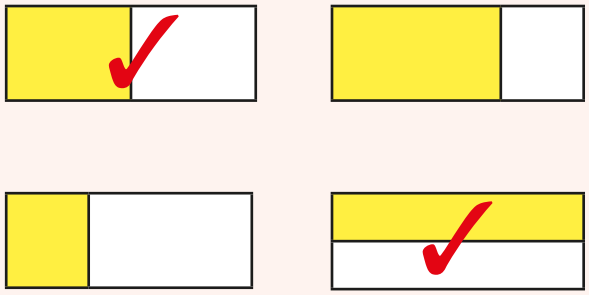

6 4 sweets

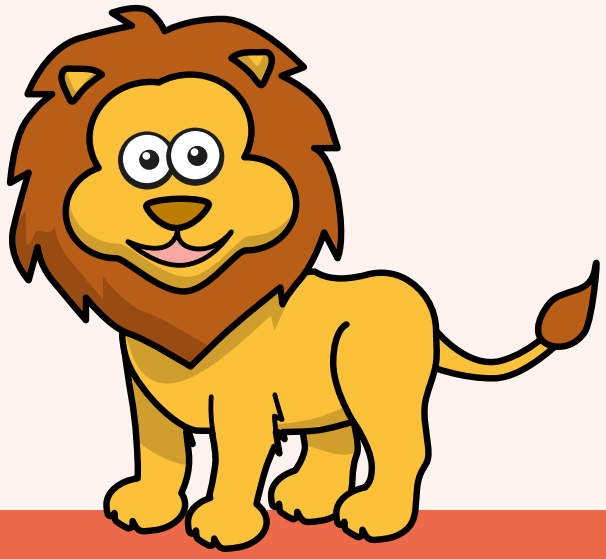

7 12 cookies

© White Rose Maths 2020