1 LENGTH AND HEIGHT

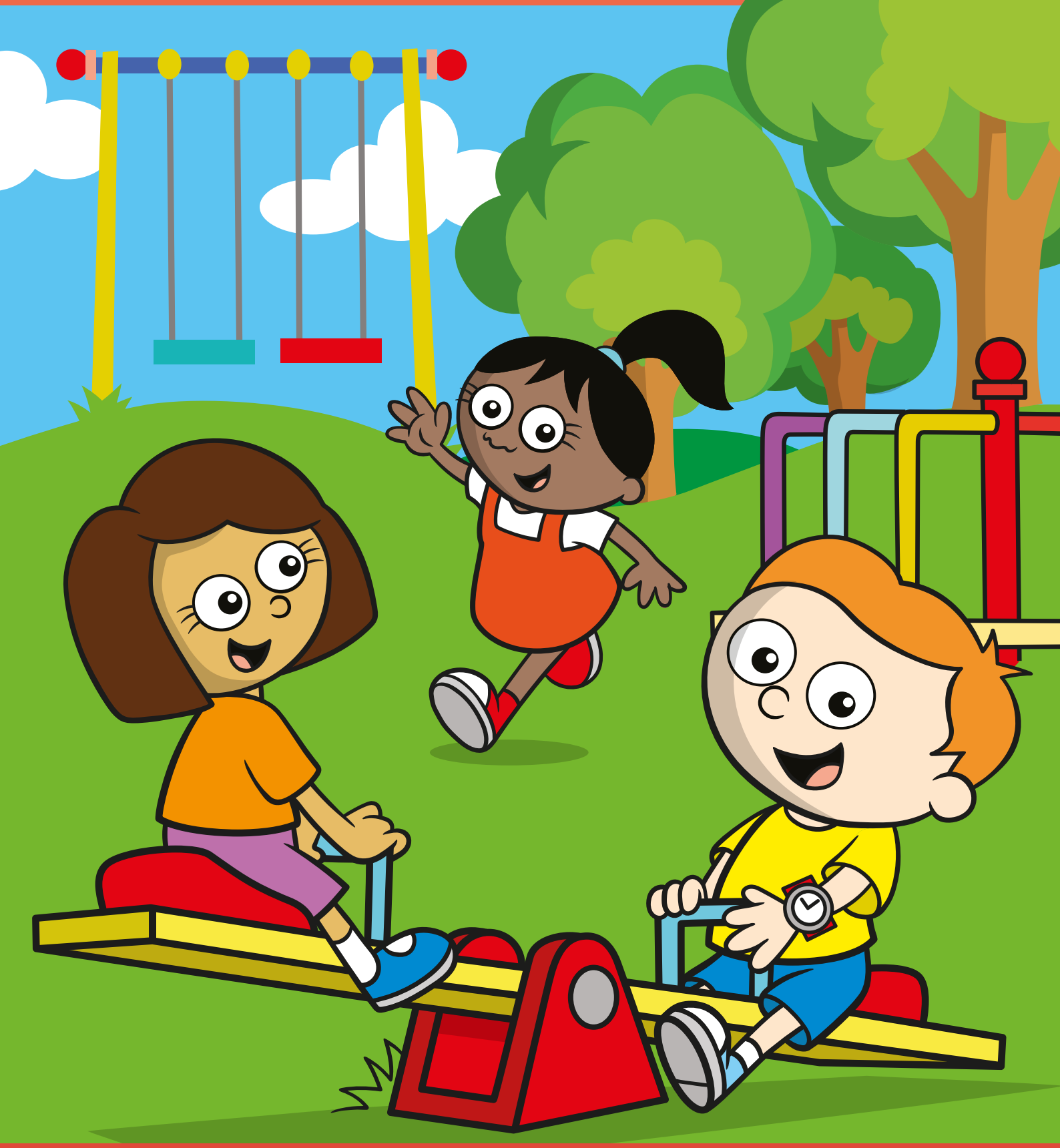

From White Rose Maths schemes for Year 1 Spring Term

BLOCK 3 - LENGTH AND HEIGHT

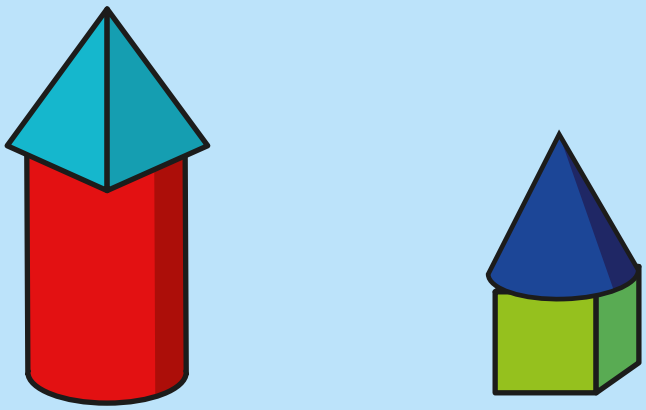

1 Circle the shortest tower.

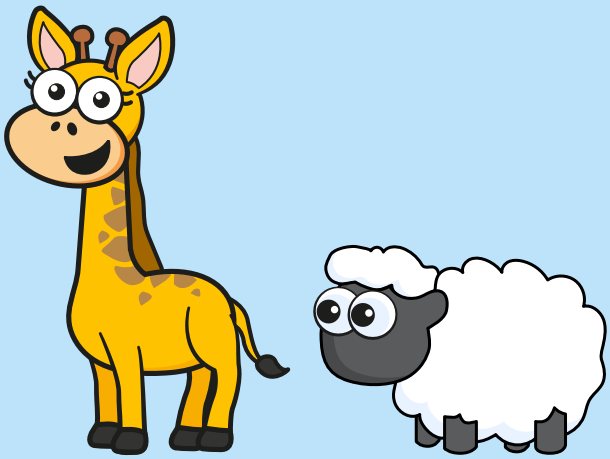

2 Choose a word to complete the sentence.

shorter

taller

The giraffe is _____ than the sheep.

© White Rose Maths 2020

3 Circle the longest pencil.

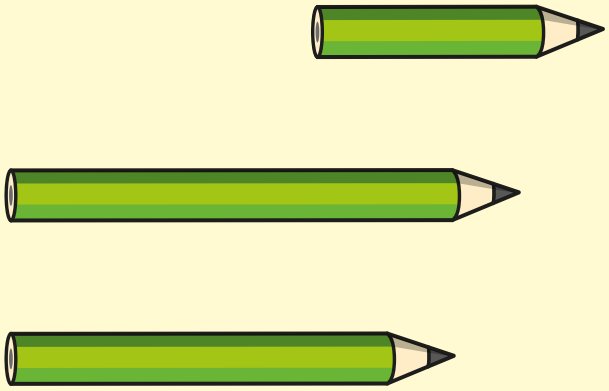

4 Dexter is measuring using squares.

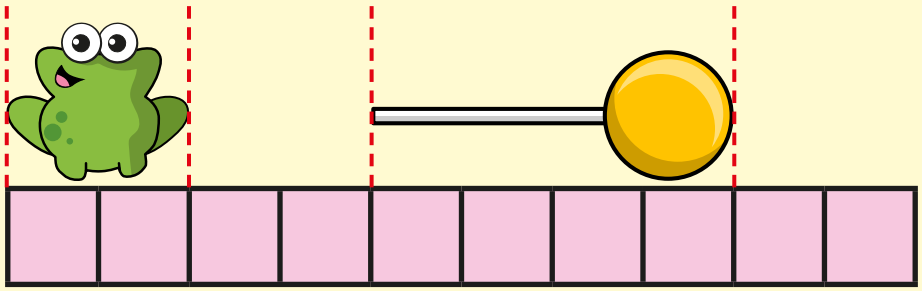

How many squares long is the lollipop?

squares

How many squares long is the frog?

squares

How much longer is the lollipop than the frog?

squares

© White Rose Maths 2020

5 Draw a taller tree and a shorter flower.

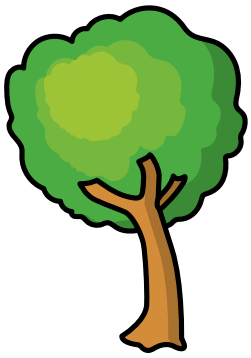

6 Tick the correct sentence.

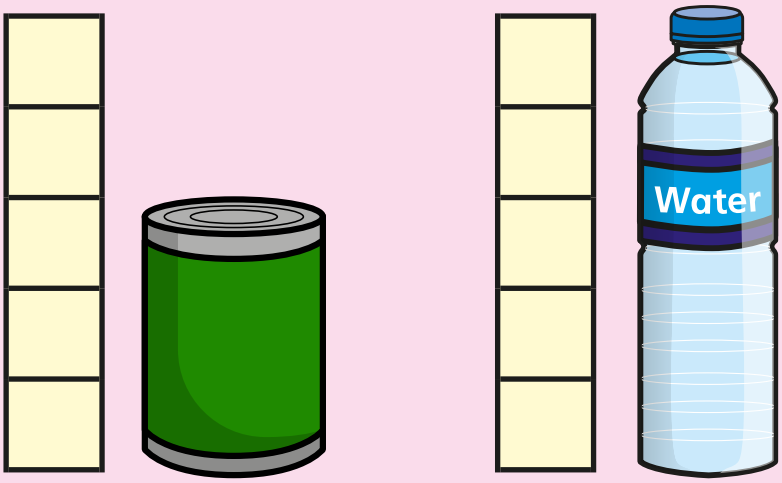

The tin is taller than the bottle. ☐

The tin is 5 squares tall. ☐

The bottle is 2 squares taller than the tin. ☐

© White Rose Maths 2020

7 Ron measures some objects.

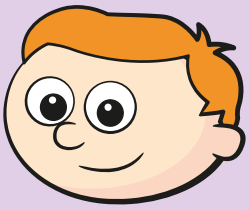

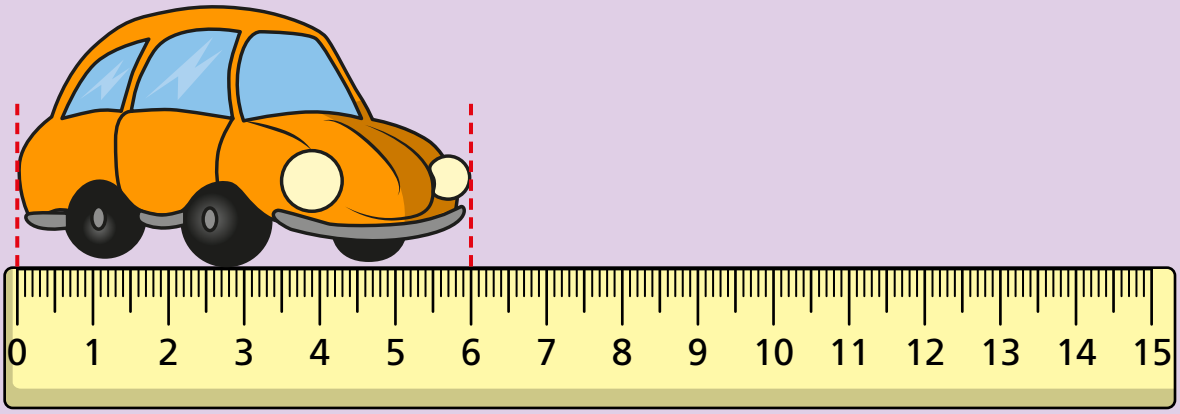

The car is ☐ cm long.

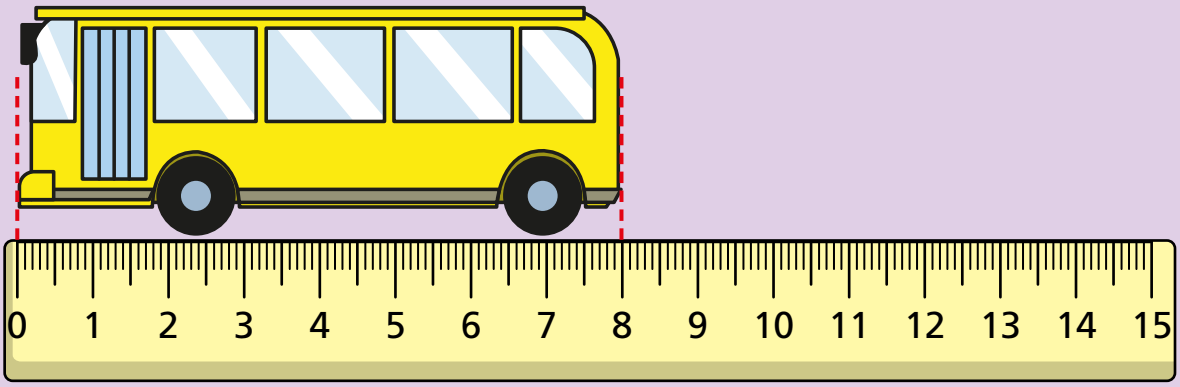

The bus is ☐ cm long.

© White Rose Maths 2020

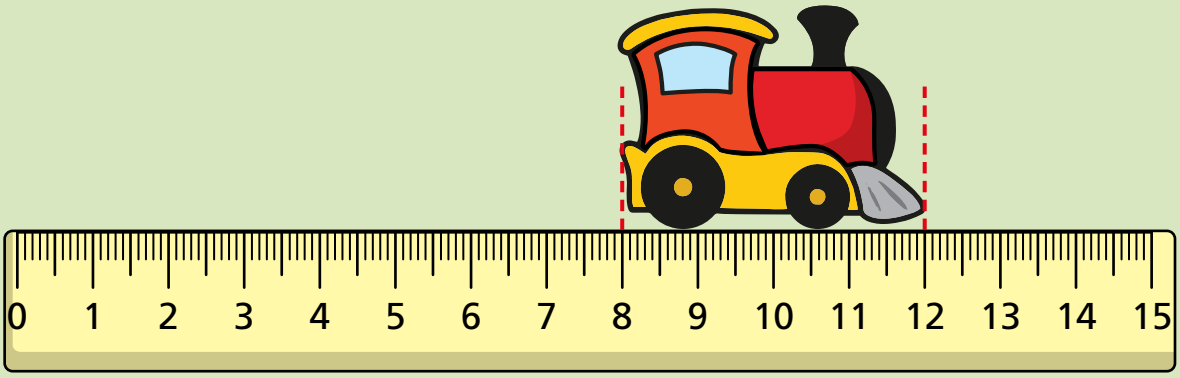

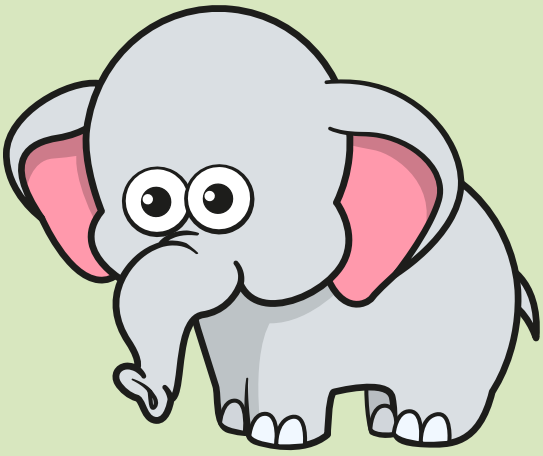

8 Is this true or false?

The train is 12 cm long.

true

false

© White Rose Maths 2020

Answers

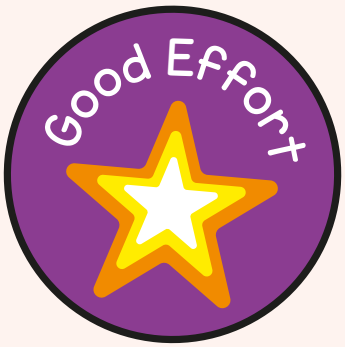

1

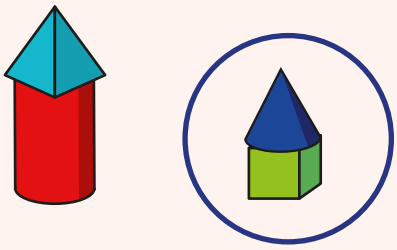

2 The giraffe is **taller** than the sheep.

3

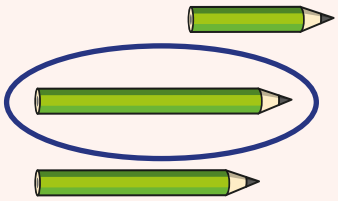

4 4 squares
2 squares
2 squares

5

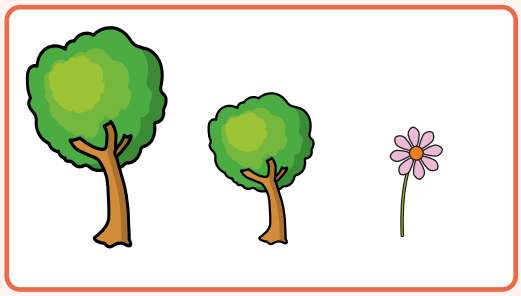

6 The bottle is 2 squares taller than the tin.

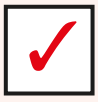

7 The car is **6** cm long.
The bus is **8** cm long.

8 **false**

© White Rose Maths 2020