1 ADDITION AND SUBTRACTION (WITHIN 10)

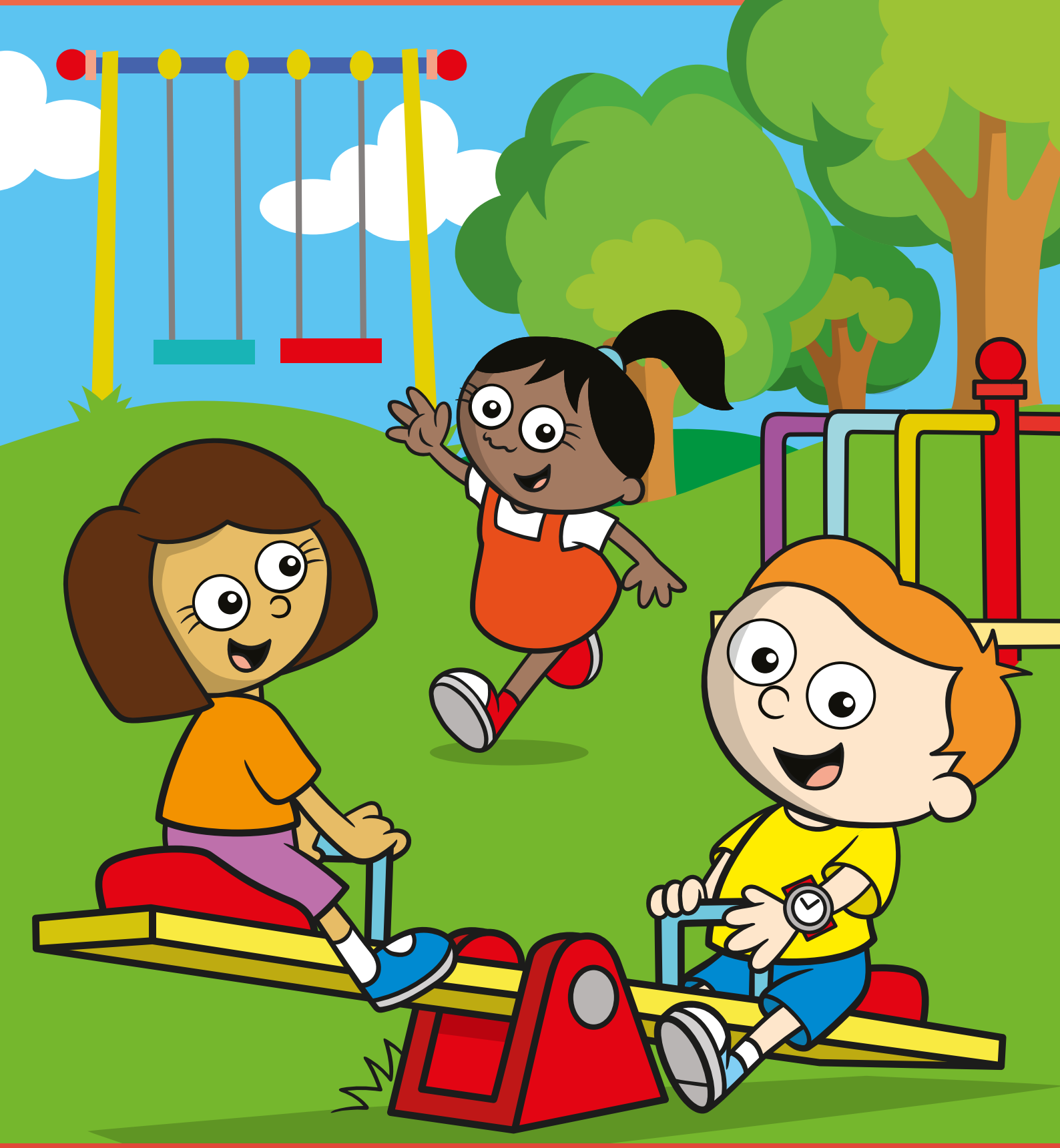

From White Rose Maths schemes for Year 1 Autumn Term

BLOCK 2 - ADDITION AND SUBTRACTION (WITHIN 10)

1 Draw counters to complete the part-whole model.

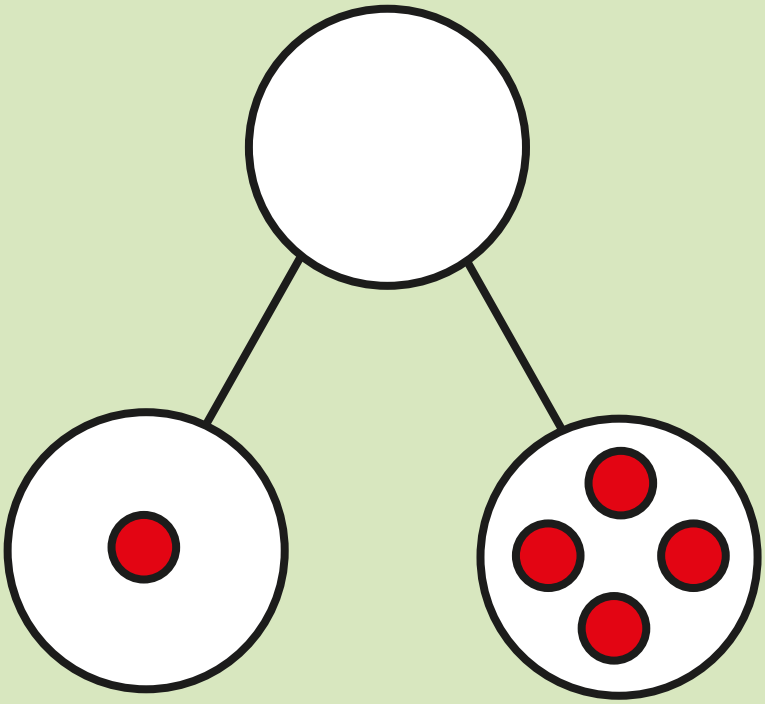

2 Complete the part-whole model.

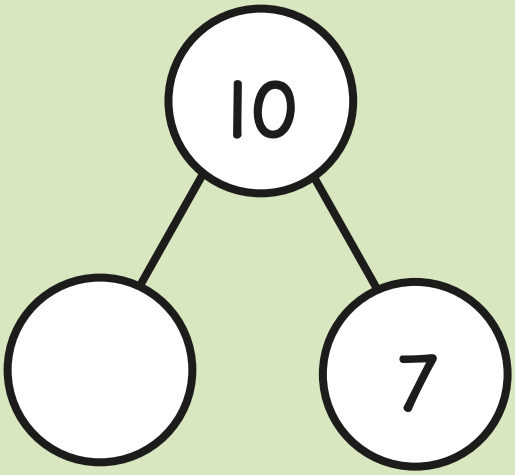

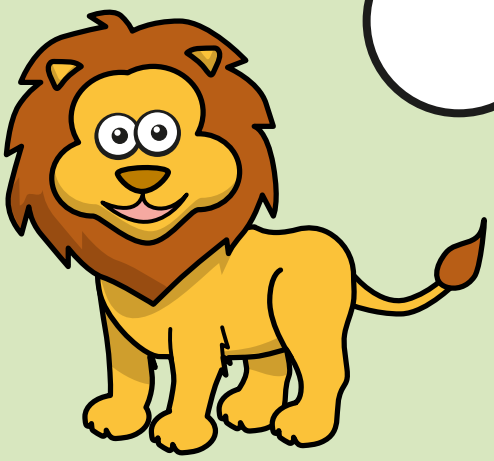

© White Rose Maths 2020

3 Complete the part-whole models.
Find two different ways.

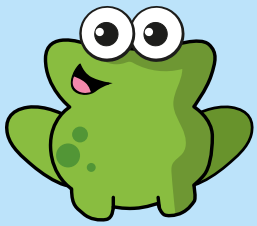

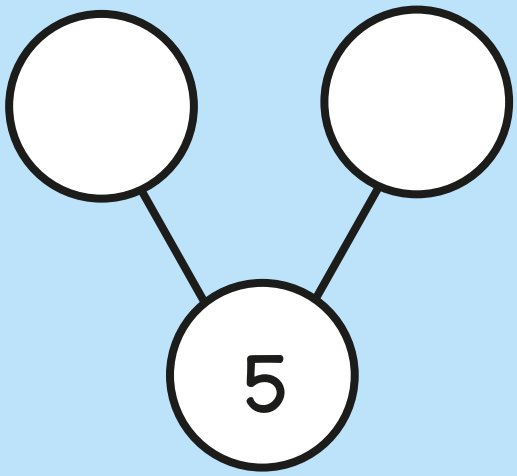

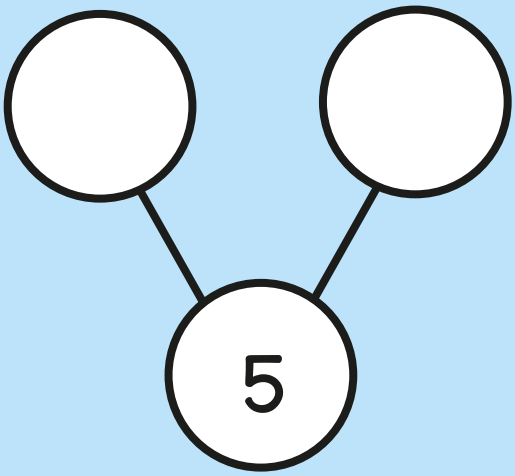

4 Use the picture to complete the number sentence.

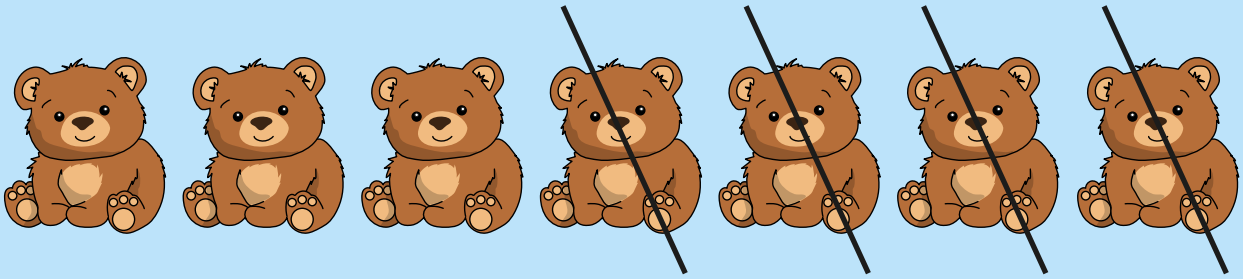

7 - ☐ = ☐

© White Rose Maths 2020

5

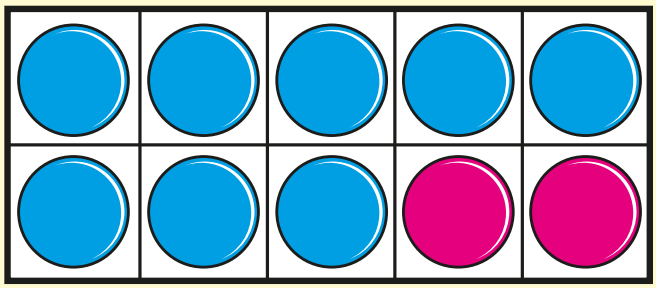

Complete the number bond.

10 = 8 + ☐

6

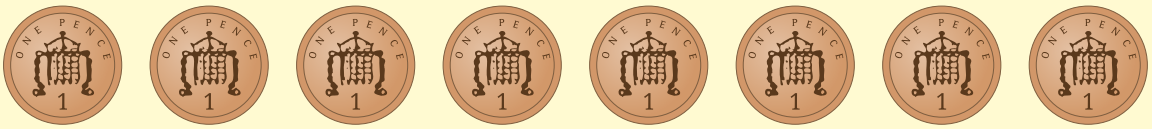

Jack has 8 pennies.

He spends 3 pennies.

How many pennies does he have left?

☐ pennies

7

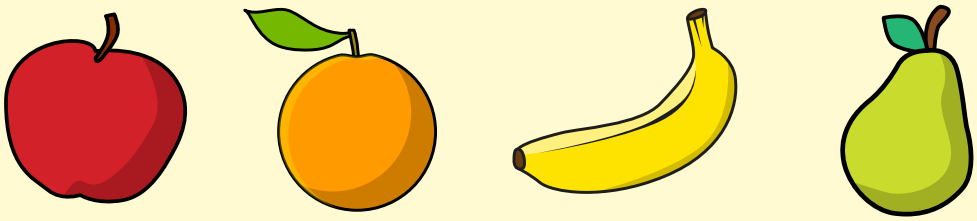

Rosie spends 10p.

Circle the two items she buys.

4p 5p 6p 7p

© White Rose Maths 2020

8

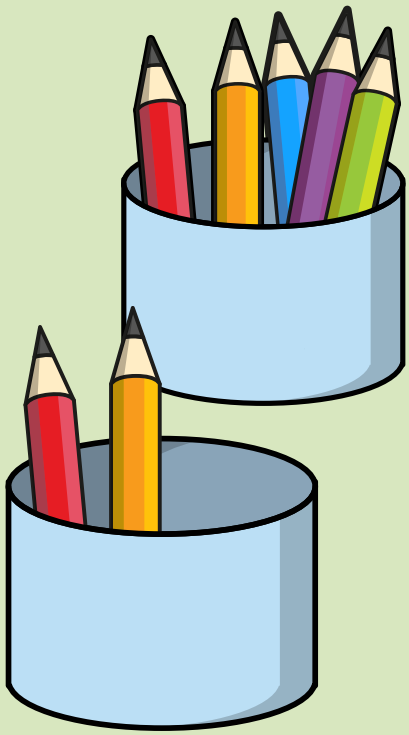

Use the picture to help you complete the number sentences.

$2 + 5 = \square$

$5 + \square = 7$

$\square = 2 + 5$

$2 = 7 - \square$

9

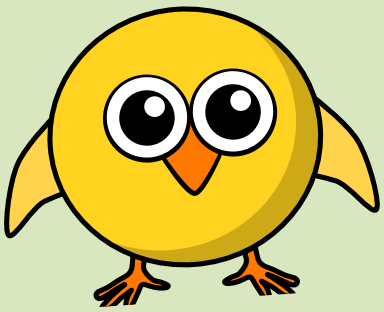

Write <, > or = to complete the number sentences.

$6 + 2 \bigcirc 7 + 2$

$8 - 0 \bigcirc 8 - 2$

© White Rose Maths 2020

Answers

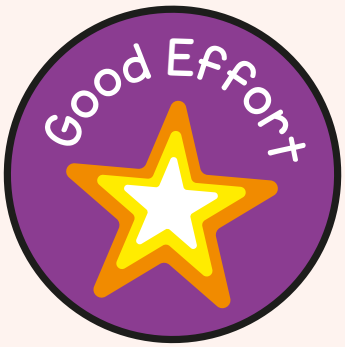

1

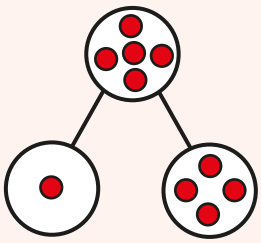

2

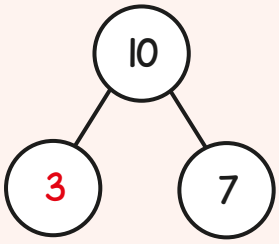

3

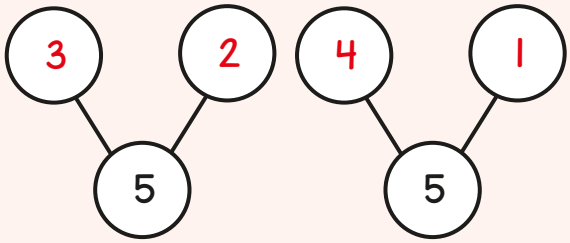

4 7 - 4 = 3

5 10 = 8 + 2

6 5 pennies

7

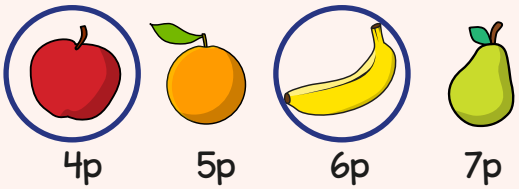

8 2 + 5 = 7
5 + 2 = 7
7 = 2 + 5
2 = 7 - 5

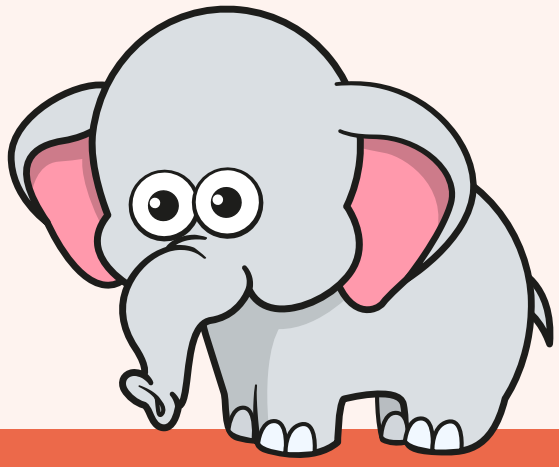

9 6 + 2 < 7 + 2
8 - 0 > 8 - 2

© White Rose Maths 2020